ANSWERS

Chapter 2

2.1 (b)

2.2 (b)

2.3 (c)

2.4 (d)

2.5 (a)

2.6 (c)

2.7 (a)

2.8 (d)

2.9 (a)

2.10 (a)

2.11 (c)

2.12 (d)

2.13 (b), (c)

2.14 (a), (e)

2.15 (b), (d)

2.16 (a), (b), (d)

2.17 (a), (b)

2.18 (b), (d)

2.19 Because, bodies differ in order of magnitude significantly in respect to the same physical quantity. For example, interatomic distances are of the order of angstroms, inter-city distances are of the order of km, and interstellar distances are of the order of light year.

© NCERT not to be republished

2.20 10^{15}

2.21 Mass spectrograph

2.22 1 u = 1.67×10^{-27} kg

2.23 Since $f(\theta)$ is a sum of different powers of θ, it has to be dimensionless

2.24 Because all other quantities of mechanics can be expressed in terms of length, mass and time through simple relations.

2.25

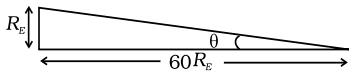

(a) $\theta = \dfrac{R_E}{60R_E} = \dfrac{1}{60}\text{rad} \simeq 1^o$

∴ Diameter of the earth as seen from the moon is about 2°.

(b) At earth-moon distance, moon is seen as (1/2)° diameter and earth is seen as 2° diameter. Hence, diameter of earth is 4 times the diameter of moon.

$$\frac{D_{earth}}{D_{moon}} = 4$$

(c) $\dfrac{r_{sun}}{r_{moon}} = 400$

(Here r stands for distance, and D for diameter.)

Sun and moon both appear to be of the same angular diameter as seen from the earth.

$$\therefore \frac{D_{sun}}{r_{sun}} = \frac{D_{moon}}{r_{moon}}$$

$$\therefore \frac{D_{sun}}{D_{moon}} = 400$$

But $\dfrac{D_{earth}}{D_{moon}} = 4 \quad \therefore \dfrac{D_{sun}}{D_{earth}} = 100$.

2.26 An atomic clock is the most precise time measuring device because atomic oscillations are repeated with a precision of 1s in 10^{13} s.

2.27 3×10^{16} s

2.28 0.01 mm

© NCERT not to be republished

2.29

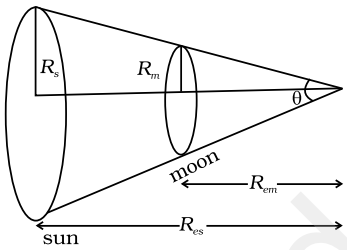

$\theta = \left(\pi R_s^{\,2} / R_{es}^{\,2}\right)\left(\pi R_m^{\,2} / R_{em}^{\,2}\right)$

$$\Rightarrow \frac{R_s}{R_m} = \frac{R_{es}}{R_{em}}$$

2.30 10^5 kg

2.31 (a) Angle or solid angle

(b) Relative density, etc.

(c) Planck's constant, universal gravitational constant, etc.

(d) Raynold number

2.32 $\theta = \dfrac{l}{r} \Rightarrow l = r\theta \Rightarrow l = 31 \times \dfrac{3.14}{6}\,\text{cm} = 16.3\,\text{cm}$

2.33 4×10^{-2} steradian

2.34 Dimensional formula of $\omega = T^{-1}$

Dimensional formula of $k = L^{-1}$

2.35 (a) Precision is given by the least count of the instrument.

For 20 oscillations, precision = 0.1 s

For 1 oscillation, precision = 0.005 s.

(b) Average time $t = \dfrac{39.6 + 39.9 + 39.5}{3}\,\text{s} = 39.6\text{s}$

Period $= \dfrac{39.6}{20} = 1.98\,\text{s}$

Max. observed error = (1.995 –1.980)s = 0.015s.

2.36 Since energy has dimensions of $ML^2\,T^{-2}$, 1J in new units becomes $\gamma^2/\alpha\beta^2$ J. Hence 5 J becomes $5\gamma^2/\alpha\beta^2$.

2.37 The dimensional part in the expression is $\dfrac{\rho r^4}{\eta l}$. Therefore, the dimensions of the right hand side comes out to be $\dfrac{[ML^{-1}T^{-2}][L^4]}{[ML^{-1}T^{-1}][L]} = \dfrac{[L^3]}{[T]}$, which is volume upon time. Hence, the formula is dimensionally correct.

2.38 The fractional error in X is

$$\frac{dX}{X} = \frac{2da}{a} + \frac{3db}{b} + \frac{2.5dc}{c} + \frac{2d(d)}{d}$$

$$= 0.235 \simeq 0.24$$

© NCERT not to be republished

Since the error is in first decimal, hence the result should be rounded off as 2.8.

2.39 Since E, l and G have dimensional formulas:

$$E \rightarrow ML^2T^{-2}$$

$$l \rightarrow ML^2T^{-1}$$

$$G \rightarrow L^3M^{-1}T^{-2}$$

Hence, P = E l^2 m^{-5} G^{-2} will have dimensions:

$$[P] = \frac{[ML^2T^{-2}][M^2L^4T^{-2}][M^2T^4]}{[M^5][L^6]}$$

$$= M^0\,L^0\,T^0$$

Thus, P is dimensionless.

2.40 M, L, T, in terms of new units become

$$M \rightarrow \sqrt{\frac{ch}{G}},\ L \rightarrow \sqrt{\frac{hG}{c^3}},\ T \rightarrow \sqrt{\frac{hG}{c^5}}$$

2.41 Given $T^2 \ \alpha \ r^3 \ \Rightarrow \ T \ \alpha \ r^{3/2}$. T is also function of g and $R \Rightarrow T \ \alpha \ g^x R^y$

$$\therefore [L^oM^oT^1] = [L^{3/2}M^oT^o][L^1M^oT^{-2}]^x\,[L^1M^oT^o]^y$$

For L, $0 = \frac{3}{2} + x + y$

For T, $1 = 0 - 2x \Rightarrow x = -\frac{1}{2}$

Therefore, $0 = \frac{3}{2} - \frac{1}{2} + y \Rightarrow y = -1$

Thus, $T = k r^{3/2} g^{-1/2} R^{-1} = \frac{k}{R}\sqrt{\frac{r^3}{g}}$

2.42 (a) Because oleic acid dissolves in alcohol but does not disssolve in water.

(b) When lycopodium powder is spread on water, it spreads on the entire surface. When a drop of the prepared solution is dropped on water, oleic acid does not dissolve in water, it spreads on the water surface pushing the lycopodium powder away to clear a circular area where the drop falls. This allows measuring the area where oleic acid spreads.

© NCERT not to be republished

(c) $\frac{1}{20}\text{mL} \times \frac{1}{20} = \frac{1}{400}\text{mL}$

(d) By means of a burette and measuring cylinder and measuring the number of drops.

(e) If n drops of the solution make 1 mL, the volume of oleic acid in one drop will be $(1/400)n$ mL.

2.43 (a) By definition of parsec

$$\therefore \text{ 1 parsec } = \left(\frac{1\text{A.U.}}{1\,\text{arc sec}}\right)$$

1 deg = 3600 arc sec

$$\therefore \text{ 1 arcsec } = \frac{\pi}{3600 \times 180} \text{ radians}$$

$$\therefore \text{ 1 parsec } = \frac{3600 \times 180}{\pi} \text{ A.U.} = 206265 \text{ A.U.} \approx 2 \times 10^5 \text{ A.U.}$$

(b) At 1 A.U. distance, sun is (1/2°) in diameter.

Therefore, at 1 parsec, star is $\frac{1/2}{2 \times 10^5}$ degree in diameter = 15 × 10^{-5} arcmin.

With 100 magnification, it should look 15 × 10^{-3} arcmin. However, due to atmospheric fluctuations, it will still look of about 1 arcmin. It can't be magnified using telescope.

(c) $\frac{D_{mars}}{D_{earth}} = \frac{1}{2}$, $\frac{D_{earth}}{D_{sun}} = \frac{1}{400}$ [from Answer 2.25 (c)]

$$\therefore \frac{D_{mars}}{D_{sun}} = \frac{1}{800}.$$

At 1 A.U. sun is seen as 1/2 degree in diameter, and mars will be seen as 1/1600 degree in diameter.

At 1/2 A.U, mars will be seen as 1/800 degree in diameter. With 100 magnification mars will be seen as 1/8 degree $= \frac{60}{8} = 7.5$ arcmin.

This is larger than resolution limit due to atmospheric fluctuations. Hence, it looks magnified.

2.44 (a) Since 1 u = 1.67 × 10^{-27} kg, its energy equivalent is 1.67×10^{-27} c^2 in SI units. When converted to eV and MeV, it turns out to be 1 u ≡ 931.5 MeV.

(b) 1 u × c^2 = 931.5 MeV.

© NCERT not to be republished

Chapter 3

3.1 (b)

3.2 (a)

3.3 (b)

3.4 (c)

3.5 (b)

3.6 (c)

3.7 (a), (c), (d)

3.8 (a), (c), (e)

3.9 (a), (d)

3.10 (a), (c)

3.11 (b), (c), (d)

3.12 (a) (iii), (b) (ii), (c) iv, (d) (i)

3.13

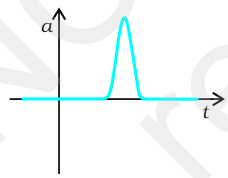

3.14 (i) $x(t) = t - \sin t$

(ii) $x(t) = \sin t$

3.15 $x(t) = A + Be^{-\gamma t}$; A > B, $\gamma > 0$ are suitably chosen positive constants.

3.16 $v = g/b$

3.17

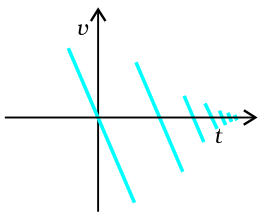

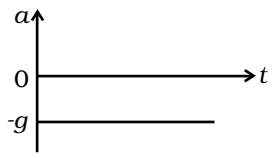

The ball is released and is falling under gravity. Acceleration is $-g$, except for the short time intervals in which the ball collides with

© NCERT not to be republished

ground, and when the impulsive force acts and produces a large acceleration.

3.18 (a) x = 0, $v = \gamma x_o$

3.19 Relative speed of cars = 45km/h, time required to meet $= \dfrac{36\,\text{km}}{45\,\text{km/h}} = 0.80\text{h}$

Thus, distance covered by the bird = 36 km/h × 0.8h = 28.8 km.

3.20

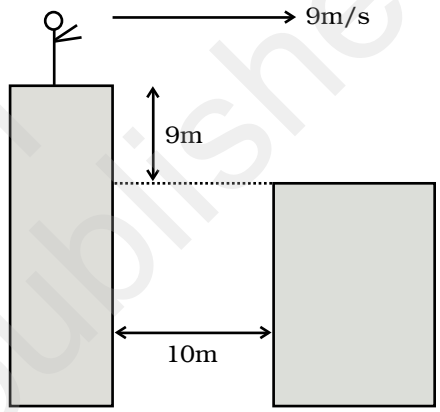

Suppose that the fall of 9 m will take time *t*. Hence

$$y - y_o = v_{oy} - \frac{gt^2}{2}$$

Since $v_{oy} = 0$,

$$t = \sqrt{\frac{2(y - y_o)}{g}} \rightarrow \sqrt{\frac{2 \times 9\,\text{m}}{10\,\text{m/s}^2}} = \sqrt{1.8} \approx 1.34 \text{ seconds.}$$

In this time, the distance moved horizontally is

$x\text{-}x_o = v_{ox}t$ = 9 m/s × 1.34s = 12.06 m.

Yes-he will land.

3.21 Both are free falling. Hence, there is no acceleration of one w.r.t. another. Therefore, relative speed remains constant (=40 m/s).

3.22

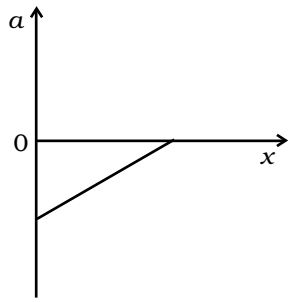

$v = (-v_o/x_o)\, x + v_o$, $a = (v_o/x_o)^2\, x - v_o^2/x_o$

The variation of *a* with *x* is shown in the figure. It is a straight line with a positive slope and a negative intercept.

3.23 (a) $v = \sqrt{2gh} = \sqrt{2 \times 10 \times 1000} = 141\,\text{m/s} = 510\,\text{km/h}.$

(b) $m = \dfrac{4\pi}{3} r^3 \rho = \dfrac{4\pi}{3}(2 \times 10^{-3})^3 (10^3) = 3.4 \times 10^{-5}\,\text{kg}.$

$P = mv \approx 4.7 \times 10^{-3}\,\text{kg m/s} \approx 5 \times 10^{-3}\,\text{kg m/s}.$

(c) Diameter $\approx 4\text{mm}$

$\Delta t \approx d / v = 28\mu\text{s} \approx 30\mu\text{s}$

(d) $F = \dfrac{\Delta P}{\Delta t} = \dfrac{4.7 \times 10^{-3}}{28 \times 10^{-6}} \approx 168\text{N} \approx 1.7 \times 10^2\,\text{N}.$

(e) Area of cross-section $= \pi d^2 / 4 \approx 0.8\text{m}^2.$

© NCERT not to be republished

With average separation of 5 cm, no. of drops that will fall almost simultaneously is $\frac{0.8\text{m}^2}{(5\times10^{-2})^2} \approx 320.$

Net force $\approx$ 54000 N (Practically drops are damped by air viscosity).

3.24 Car behind the truck

Regardation of truck $= \frac{20}{5} = 4\text{ms}^{-2}$

Regardation of car $= \frac{20}{3}\text{ms}^{-2}$

Let the truck be at a distance x from the car when breaks are applied

Distance of truck from A at $t > 0.5$ s is $x + 20t - 2t^2$.

Distance of car from A is $10 + 20(t - 0.5) - \frac{10}{3}(t - 0.5)^2$.

If the two meet

$$x + 20t - 2t^2 = 10 + 20t - 10 - \frac{10}{3}t^2 + \frac{10}{3}t - 0.25\times\frac{10}{3}.$$

$$x = -\frac{4}{3}t^2 + \frac{10}{3}t - \frac{5}{6}.$$

To find x_{min},

$$\frac{dx}{dt} = -\frac{8}{3}t + \frac{10}{3} = 0$$

which gives $t_{min} = \frac{10}{8} = \frac{5}{4}$ s.

Therefore, $x_{min} = -\frac{4}{3}\left(\frac{5}{4}\right)^2 + \frac{10}{3}\times\frac{5}{4} - \frac{5}{6} = \frac{5}{4}$.

Therefore, $x > 1.25$m.

Second method: This method does not require the use of calculus.

If the car is behind the truck,

$V_{car} = 20 - (20/3)(t - 0.5)$ for $t > 0.5$ s as car declerate only after 0.5 s.

$V_{truck} = 20 - 4t$

Find t from equating the two or from velocity vs time graph. This yields $t = 5/4$ s.

In this time truck would travel truck,

$S_{truck} = 20(5/4) - (1/2)(4)(5/4)^2 = 21.875$m

© NCERT not to be republished

and car would travel, S_{car} = 20(0.5) + 20(5/4 – 0.5) – $\left(\frac{1}{2}\right)(20/3)\times\left(\frac{5}{4}-0.5\right)^2 = 23.125\text{m}$

Thus $S_{car} - S_{truck}$ = 1.25m.

If the car maintains this distance initially, its speed after 1.25s will he always less than that of truck and hence collision never occurs.

3.25 (a) (3/2)s, (b) (9/4)s, (c) 0,3s, (d) 6 cycles.

3.26 v_1=20 m/s, v_2 = 10m/s, time difference = 1s.

Chapter 4

4.1 (b)

4.2 (d)

4.3 (b)

4.4 (b)

4.5 (c)

4.6 (b)

4.7 (d)

4.8 (c)

4.9 (c)

4.10 (b)

4.11 (a), (b)

4.12 (c)

4.13 (a), (c)

4.14 (a), (b), (c)

4.15 (b), (d)

4.16 $\frac{v^2}{R}$ in the direction **RO**.

4.17 The students may discuss with their teachers and find answer.

4.18 (a) Just before it hits the ground.

© NCERT not to be republished

(b) At the highest point reached.
(c) $a = g$ = constant.

4.19 acceleration – g.

velocity – zero.

4.20 Since **B** × **C** is perpendicular to plane of **B** and **C**, cross product of any vector will lie in the plane of **B** and **C**.

4.21

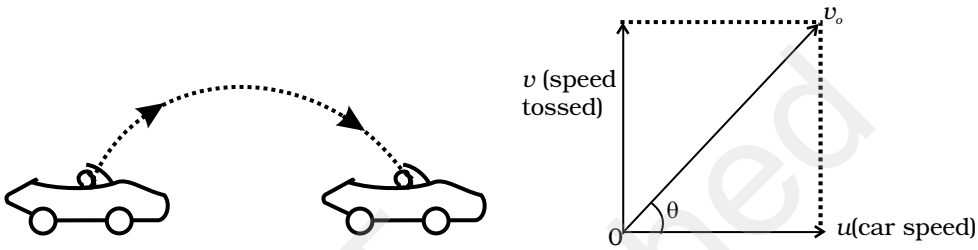

For a ground-based observer, the ball is a projectile with speed v_o and the angle of projection θ with horizontal in as shown above.

4.22

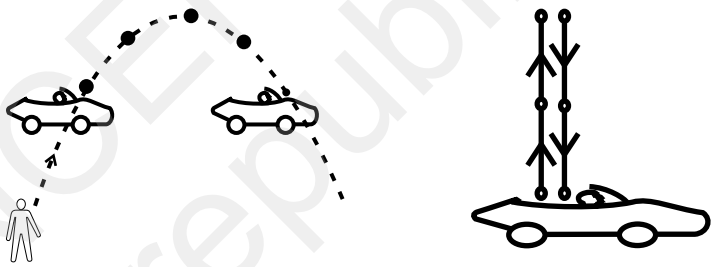

(a) (b)

Since the speed of car matches with the horizontal speed of the projectile, boy sitting in the car will see only vertical component of motion as shown in Fig (b).

4.23

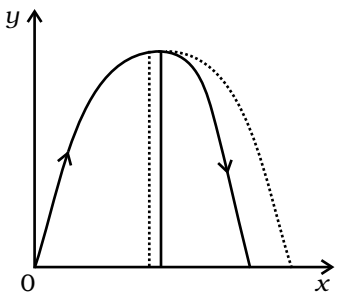

Due to air resistance, particle energy as well as horizontal component of velocity keep on decreasing making the fall steeper than rise as shown in the figure.

4.24 $R = v_o\sqrt{\dfrac{2H}{g}}, \phi = \tan^{-1}\left(\dfrac{H}{R}\right) = \tan^{-1}\left(\dfrac{1}{v_o}\sqrt{\dfrac{gH}{2}}\right) = 23°12'$

4.25 Acceleration $\dfrac{v^2}{R} = \dfrac{4\pi^2 R}{T^2}$

© NCERT not to be republished

4.26 (a) matches with (iv)

(b) matches with (iii)

(c) matches with (i)

(d) matches with (ii)

4.27 (a) matches with (ii)

(b) matches with (i)

(c) matches with (iv)

(d) matches with (iii)

4.28 (a) matches with (iv)

(b) matches with (iii)

(c) matches with (i)

(d) matches with (ii)

4.29 The minimm vertical velocity required for crossing the hill is given by

$v_{\perp}^2 \geq 2gh = 10{,}000$

$v_{\perp} > 100$ m/s

As canon can haul packets with a speed of 125m/s, so the maximum value of horizontal velocity, $v_{\parallel}$ will be

$v_{\parallel} = \sqrt{125^2 - 100^2} = 75\,\text{m/s}$

The time taken to reach the top of the hill with velocity $v_{\perp}$ is given by

$\frac{1}{2}gT^2 = h \Rightarrow T = 10\,\text{s}.$

In 10s the horizontal distance covered = 750 m.

So cannon has to be moved through a distance of 50 m on the ground.

So total time taken (shortest) by the packet to reach ground across the hill $= \frac{50}{2}\text{s} + 10\text{s} + 10\text{s}$ = 45 s.

4.31 (a) $L = \dfrac{2v_o^{\,2}\sin\beta\cos(\alpha+\beta)}{g\cos^2\alpha}$

(b) $T = \dfrac{2v_o\sin\beta}{g\cos\alpha}$

(c) $\beta = \dfrac{\pi}{4} - \dfrac{\alpha}{2}$

4.32 $\dfrac{Av_0^2}{g}\sin\theta$

© NCERT not to be republished

4.33 $\mathbf{V}_r = 5\hat{\mathbf{i}} - 5\hat{\mathbf{j}}$

4.34 (a) $5\,\text{m/s}$ *at* $37°$ to N.

(b) (i) $\tan^{-1}\left(3/\sqrt{7}\right)$ of N, (ii) $\sqrt{7}$ m/s

(c) in case (i) he reaches the opposite bank in shortest time.

4.35 (a) $\tan^{-1}\left(\dfrac{v_o \sin\theta}{v_o \cos\theta + u}\right)$

(b) $\dfrac{2v_o \sin\theta}{g}$

(c) $R = \dfrac{2v_o \sin\theta (v_o \cos\theta + u)}{g}$

(d) $\theta_{\max} = \cos^{-1}\left[\dfrac{-u + \sqrt{u^2 + 8v_o^2}}{4v_o}\right]$

(e) $\theta_{\max} = 60^o$ *for* $u = v_o$.

$\theta_{\max} = 45^o$ *for* $u = 0$.

$u < v_o$

$$\therefore\ \theta_{\max} \approx \cos^{-1}\left(\frac{1}{\sqrt{2}} - \frac{u}{4v_o}\right) = \pi/4 \quad (\text{if } u \ll v_o)$$

$$u > v_o \quad \theta_{\max} \approx \cos^{-1}\left[\frac{v_o}{u}\right] = \pi/2 \quad (v_o \ll u)$$

(f) $\theta_{\max} \gtrsim 45°$.

4.36 $\mathbf{V} = \omega\hat{\mathbf{r}} + \omega\theta\hat{\boldsymbol{\theta}}$ *and* $\mathbf{a} = \left(\dfrac{d^2\theta}{dt^2} - \omega^2\theta\right)\hat{\mathbf{r}} + \left(\theta\dfrac{d^2\theta}{dt^2} + 2\omega^2\right)\hat{\boldsymbol{\theta}}$

4.37

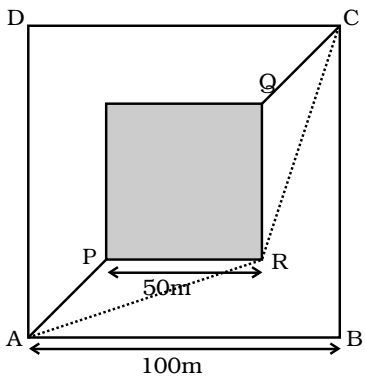

Consider the straight line path APQC through the sand.

Time taken to go from A to C via this path

$$T_{\text{sand}} = \frac{AP + QC}{1} + \frac{PQ}{v}$$

$$= \frac{25\sqrt{2} + 25\sqrt{2}}{1} + \frac{50\sqrt{2}}{v}$$

$$= 50\sqrt{2}\left[\frac{1}{v} + 1\right]$$

The shortest path outside the sand will be ARC.

© NCERT not to be republished

Time taken to go from A to C via this path

$$= T_{outside} = \frac{AR + RC}{1} \text{ s}$$

$$= 2\sqrt{75^2 + 25^2} \text{ s}$$

$$= 2 \times 25\sqrt{10} \text{ s}$$

For $T_{sand} < T_{outside}$, $50\sqrt{2}\left[\frac{1}{v} + 1\right] < 2 \times 25\sqrt{10}$

$$\Rightarrow \frac{1}{v} + 1 < \sqrt{5}$$

$$\Rightarrow \frac{1}{v} < \sqrt{5} - 1 \text{ or } v > \frac{1}{\sqrt{5} - 1} \approx 0.81 \text{ m/s.}$$

Chapter 5

5.1 (c)

5.2 (b)

5.3 (c)

5.4 (c)

5.5 (d)

5.6 (c)

5.7 (a)

5.8 (b)

5.9 (b)

5.10 (a), (b) and (d)

5.11 (a), (b), (d) and (e)

5.12 (b) and (d)

5.13 (b), (c)

5.14 (c), (d)

5.15 (a), (c)

5.16 Yes, due to the principle of conservation of momentum.

Initial momentum = 50.5 × 5 kg m s^{-1}

© NCERT not to be republished

Final momentum = (50 v + 0.5 × 15) kg m s^{-1}

v = 4.9 m s^{-1}, change in speed = 0.1 m s^{-1}

5.17 Let R be the reading of the scale, in newtons.

Effective downward acceleration $= \dfrac{50g - R}{50} = g$

$R = 5g$ = 50N. (The weighing scale will show 5 kg).

5.18 Zero; $-\dfrac{3}{2}$ kg m s^{-1}

5.19 The only retarding force that acts on him, if he is not using a seat belt comes from the friction exerted by the seat. This is not enough to prevent him from moving forward when the vehicle is brought to a sudden halt.

5.20 $\mathbf{p} = 8\hat{\mathbf{i}} + 8\hat{\mathbf{j}}$, $\mathbf{F} = (4\hat{\mathbf{i}} + 8\hat{\mathbf{j}})$N

5.21

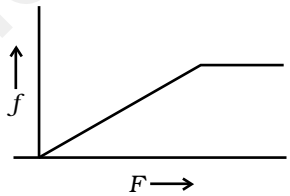

$f = F$ until the block is stationary.

f remains constant if F increases beyond this point and the block starts moving.

5.22 In transportation, the vehicle say a truck, may need to halt suddenly. To bring a fragile material, like porcelain object to a sudden halt means applying a large force and this is likely to damage the object. If it is wrapped up in say, straw, the object can travel some distance as the straw is soft before coming to a halt. The force needed to achieve this is less, thus reducing the possibility of damage.

5.23 The body of the child is brought to a sudden halt when she/he falls on a cement floor. The mud floor yields and the body travels some distance before it comes to rest , which takes some time. This means the force which brings the child to rest is less for the fall on a mud floor, as the change in momentum is brought about over a longer period.

5.24 (a) 12.5 N s (b) 18.75 kg m s^{-1}

5.25 $f = \mu R = \mu mg \cos\theta$ is the force of friction, if θ is angle made by the slope. If θ is small, force of friction is high and there is less chance of skidding. The road straight up would have a larger slope.

5.26 AB, because force on the upper thread will be equal to sum of the weight of the body and the applied force.

© NCERT not to be republished

5.27 If the force is large and sudden, thread CD breaks because as CD is jerked, the pull is not transmitted to AB instantaneously (transmission depends on the elastic properties of the body). Therefore, before the mass moves, CD breaks.

5.28 T_1 = 94.4 N, T_2 = 35.4 N

5.29 W = 50 N

5.30 If F is the force of the finger on the book, $F = N$, the normal reaction of the wall on the book. The minimum upward frictional force needed to ensure that the book does not fall is Mg. The frictional force = μN. Thus, minimum value of $F = \dfrac{Mg}{\mu}$.

5.31 0.4 m s^{-1}

5.32 $x = t,\ y = t^2$

$a_x = 0,\quad a_y = 2\,\text{m s}^{-1}$

F = 0.5×2 = 1N. along y-axis.

5.33 $t = \dfrac{2V}{g+a} = \dfrac{2\times 20}{10+2} = \dfrac{40}{12} = \dfrac{10}{3} = 3.33\,\text{s}.$

5.34

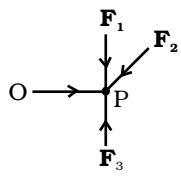

(a) Since the body is moving with no acceleration, the sum of the forces is zero $\mathbf{F_1} + \mathbf{F_2} + \mathbf{F_3} = 0$. Let $\mathbf{F_1}, \mathbf{F_2}, \mathbf{F_3}$ be the three forces passing through a point. Let $\mathbf{F_1}$ and $\mathbf{F_2}$ be in the plane A (one can always draw a plane having two intersecting lines such that the two lines lie on the plane). Then $\mathbf{F_1} + \mathbf{F_2}$ must be in the plane A. Since $\mathbf{F_3} = -(\mathbf{F_1} + \mathbf{F_2})$, $\mathbf{F_3}$ is also in the plane A.

(b) Consider the torque of the forces about P. Since all the forces pass through P, the torque is zero. Now consider torque about another point 0. Then torque about 0 is

Torque $= \mathbf{OP} \times (\mathbf{F_1} + \mathbf{F_2} + \mathbf{F_3})$

Since $\mathbf{F_1} + \mathbf{F_2} + \mathbf{F_3} = 0$, torque = 0

5.35 **General case**

$s = \dfrac{1}{2}at^2 \Rightarrow t = \sqrt{2s/a}$

Smooth case

Acceleration $a = g\sin\theta = g/\sqrt{2}$

$\therefore t_1 = \sqrt{2\sqrt{2}s/g}$

© NCERT not to be republished

Rough case

Acceleration $a = g\sin\theta - \mu g\cos\theta$

$$= (1-\mu)g/\sqrt{2}$$

$$\therefore t_2 = \sqrt{\frac{2\sqrt{2}s}{(1-\mu)g}} = pt_1 = p\sqrt{\frac{2\sqrt{2}s}{g}}$$

$$\Rightarrow \frac{1}{1-\mu} = p^2 \Rightarrow \mu = 1 - \frac{1}{p^2}$$

5.36 $v_x = 2t \quad 0 < t \le 1 \qquad v_y = t \quad 0 < t < 1\text{s}$

$= 2(2-t) \quad 1 < t < 2 \qquad = 1 \; 1 < t$

$= 0 \quad 2 < t$

$F_x = 2; \quad 0 < t < 1 \qquad F_y = 1 \quad 0 < t < 1\text{s}$

$= -2; \quad 1\text{s} < t < 2\text{s} \qquad = 0 \quad 1\text{s} < t$

$= 0; \quad 2\text{s} < t$

$\mathbf{F} = 2\hat{\mathbf{i}} + \hat{\mathbf{j}} \quad 0 < t < 1\text{s}$

$= -2\hat{\mathbf{i}} \quad 1\text{s} < t < 2\text{s}$

$= 0 \quad 2\text{s} < t$

5.37 For DEF

$$\cancel{m}\frac{v^2}{R} = \cancel{m}g\mu$$

$$v_{\max} = \sqrt{g\mu R} = \sqrt{100} = 10\,\text{m s}^{-1}$$

For ABC

$$\frac{v^2}{2R} = g\mu,\; v = \sqrt{200} = 14.14\,\text{m s}^{-1}$$

Time for DEF $= \frac{\pi}{2} \times \frac{100}{10} = 5\pi\text{s}$

Time for ABC $= \frac{3\pi}{2}\frac{200}{14.14} = \frac{300\pi}{14.14}\text{s}$

For FA and DC $= 2 \times \frac{100}{50} = 4\text{s}$

Total time $= 5\pi + \frac{300\pi}{14.14} + 4 = 86.3\text{s}$

5.38 $\frac{d\mathbf{r}}{dt} = \mathbf{v} = -\hat{\mathbf{i}}\,\omega A\sin\omega t + \hat{\mathbf{j}}\,\omega B\cos\omega t$

$$\frac{d\mathbf{v}}{dt} = \mathbf{a} = -\omega^2\mathbf{r};\; \mathbf{F} = -m\omega^2\mathbf{r}$$

© NCERT not to be republished

$$x = A\cos\omega t,\ \ y = B\sin\omega t \Rightarrow \frac{x^2}{A^2} + \frac{y^2}{B^2} = 1$$

5.39 For (a) $\frac{1}{2}v_z^{\ 2} = gH \qquad v_z = \sqrt{2gH}$

Speed at ground = $\sqrt{v_s^{\ 2} + v_z^{\ 2}} = \sqrt{v_s^{\ 2} + 2gH}$

For (b) also $\left[\frac{1}{2}mv_s^{\ 2} + mgH\right]$ is the total energy of the ball when it hits the ground.

So the speed would be the same for both (a) and (b).

5.40 $F_2 = \frac{F_3 + F_4}{\sqrt{2}} = \frac{2+1}{\sqrt{2}} = \frac{3}{\sqrt{2}}$ N

$F_1 + \frac{F_3}{\sqrt{2}} = \frac{F_4}{\sqrt{2}}$

$F_1 = \frac{F_4 - F_3}{\sqrt{2}} = \frac{1}{\sqrt{2}}$ N

5.41 (a) $\theta = \tan^{-1}\mu$

(b) $mg\ \sin\alpha - \mu mg\cos\alpha$

(c) $mg(\sin\alpha + \mu\cos\alpha)$

(d) $mg\ (\sin\theta + \mu\cos\theta) + ma.$

5.42 (a) F - (500 ×10) = (500 × 15) or F = 12.5 × 10^3 N, where F is the upward reaction of the floor and is equal to the force downwards on the floor, by Newton's 3rd law of motion

(b) R - (2500 × 10) = (2500 × 15) or R = 6.25 × 10^4 N, action of the air on the system, upwards. The action of the rotor on the surrounding air is 6.25 × 10^4 N downwards.

(c) Force on the helicopter due to the air = 6.25 × 10^4 N upwards.

© NCERT not to be republished

Chapter 6

6.1 (b)

6.2 (c)

6.3 (d)

6.4 (c)

6.5 (c)

6.6 (c)

6.7 (c)

6.8 (b)

6.9 (b)

6.10 (b)

6.11 (b) as displacement $\alpha\ t^{3/2}$

6.12 (d)

6.13 (d)

6.14 (a)

6.15 (b)

6.16 (d)

6.17 (b)

6.18 (c)

6.19 (b), (d)

6.20 (b), (d), (f)

6.21 (c)

6.22 Yes, No.

6.23 To prevent elevator from falling freely under gravity.

6.24 (a) Positive, (b) Negative

6.25 Work done against gravity in moving along horizontal road is zero .

6.26 No, because resistive force of air also acts on the body which is a non-conservative force. So the gain in KE would be smaller than the loss in PE.

6.27 No, work done over each closed path is necessarily zero only if all the forces acting on the system are conservative.

© NCERT not to be republished

6.28 (b) Total linear momentum.

While balls are in contact, there may be deformation which means elastic potential energy which came from part of KE. Momentum is always conserved.

6.29 $\text{Power} = \dfrac{mgh}{T} = \dfrac{100 \times 9.8 \times 10}{20}\,\text{W} = 490\text{W}$

6.30 $P = \dfrac{\Delta E}{\Delta t} = \dfrac{0.5 \times 72}{60} = 0.6$ watts

6.31 A charged particle moving in an uniform magnetic field.

6.32 Work done = change in KE
Both bodies had same KE and hence same amount of work is needed to be done. Since force aplied is same, they would come to rest within the same distance.

6.33 (a) Straight line: vertical, downward
(b) Parabolic path with vertex at C.
(c) Parabolic path with vertex higher than C.

6.34

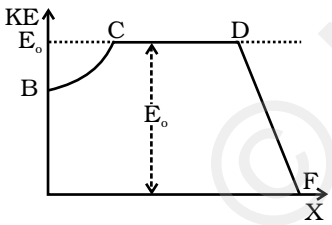

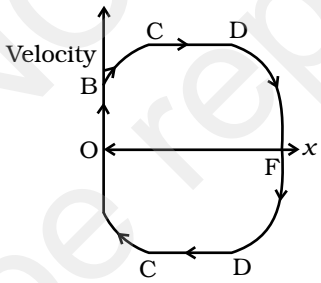

6.35 (a) For head on collission:

Conservation of momentum $\Rightarrow 2mv_0 = mv_1 + mv_2$

Or $2v_0 = v_1 + v_2$

and $e = \dfrac{v_2 - v_1}{2v_0} \Rightarrow v_2 = v_1 + 2v_0 e$

$\therefore \quad 2v_1 = 2v_0 - 2ev_0$

$\therefore \quad v_1 = v_0(1 - e)$

Since $e < 1 \Rightarrow v_1$ has the same sign as v_0, therefore the ball moves on after collission.

(b)

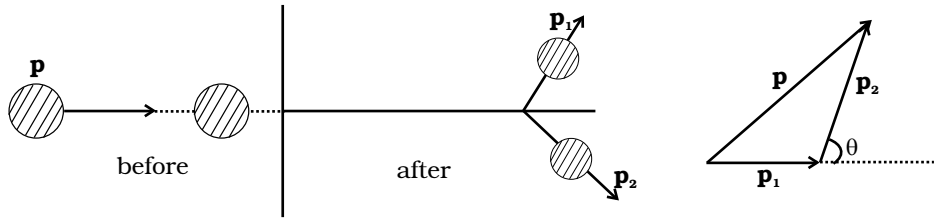

Conservation of momentum $\Rightarrow \mathbf{p} = \mathbf{p}_1 + \mathbf{p}_2$

But KE is lost $\Rightarrow \dfrac{p^2}{2m} > \dfrac{p_2^{\,2}}{2m} + \dfrac{p_2^{\,2}}{2m}$

© NCERT not to be republished

$\therefore\ p^2 > p_1^2 + p_2^2$

Thus **p**, $\mathbf{p}_1$ and $\mathbf{p}_2$ are related as shown in the figure.

θ is acute (less than 90°) ($p^2 = p_1^2 + p_2^2$ would give $\theta = 90°$)

6.36 Region A : No, as KE will become negative.

Region B : Yes, total energy can be greater than PE for non zero K.E.

Region C : Yes, KE can be greater than total energy if its PE is negative.

Region D : Yes, as PE can be greater than KE.

6.37 (a) Ball A transfers its entire momentum to the ball on the table and does not rise at all.

(b) $v = \sqrt{2gh} = 4.42\text{m/s}$

6.38 (a) Loss of PE = $mgh = 1 \times 10^{-3} \times 10 \times 10^{-3} = 10\text{J}$

(b) Gain in KE = $\frac{1}{2}mv^2 = \frac{1}{2} \times 10^{-3} \times 2500 = 1.25\text{J}$

(c) No, because a part of PE is used up in doing work against the viscous drag of air.

6.39 (b)

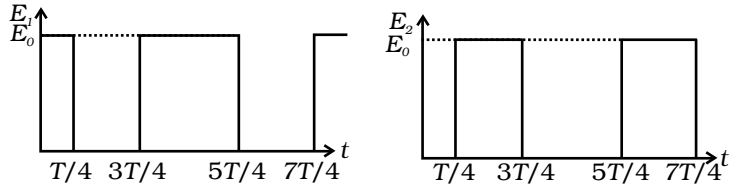

6.40 $m = 3.0 \times 10^{-5}$ kg $\rho = 10^{-3}$ kg/m² $v = 9$ m/s

$A = 1\text{m}^2$ h = 100 cm $\Rightarrow n = 1\text{m}^3$

$M = \rho v = 10^{-3}$ kg, $E = \frac{1}{2}Mv^2 = \frac{1}{2} \times 10^3 \times (9)^2 = 4.05 \times 10^4$ J.

© NCERT not to be republished

6.41 $KE = \frac{1}{2}mv^2 \cong \frac{1}{2} \times 5 \times 10^4 \times 10^2$

$= 2.5 \times 10^5$ J.

10% of this is stored in the spring.

$\frac{1}{2}kx^2 = 2.5 \times 10^4$

$x = 1$ m

$k = 5 \times 10^4$ N/m.

6.42 In 6 km there are 6000 steps.

$\therefore E = 6000\ (mg)h$

$= 6000 \times 600 \times 0.25$

$= 9 \times 10^5$J.

This is 10 % of intake.

$\therefore$ Intake energy = 10 E = 9×10^6J.

6.43 With 0.5 efficiency, 1 litre generates 1.5×10^7J, which is used for 15 km drive.

$\therefore F\,d = 1.5 \times 10^7$J. with $d = 15000$ m

$\therefore F = 1000$ N : force of friction.

6.44 (a) $W_g = mg \sin\theta\, d = 1 \times 10 \times 0.5 \times 10 = 50$ J.

(b) $W_f = \mu\, mg \cos\theta\ d = 0.1 \times 10 \times 0.866 \times 10 = 8.66$ J.

(c) $\Delta U = mgh = 1 \times 10 \times 5 = 50$ J

(d) $a = \{F - (mg\sin\theta + \mu mg\cos\theta)\} = [10 - 5.87]$

$= 4.13$ m/s^2

$v = u + at$ or $v^2 = u^2 + 2ad$

$\Delta K = \frac{1}{2}mv^2 - \frac{1}{2}mu^2 = mad = 41.3$ J

(e) $W = F\,d = 100$ J

6.45 (a) Energy is conserved for balls 1 and 3.

(b) Ball 1 acquires rotational energy, ball 2 loses energy by friction. They cannot cross at C. Ball 3 can cross over.

© NCERT not to be republished

(c) Ball 1, 2 turn back before reaching C. Because of loss of energy, ball 2 cannot reach back to A. Ball 1 has a rotational motion in "wrong" sense when it reaches B. It cannot roll back to A, because of kinetic friction.

6.46 $$(KE)_{t+\Delta t} = \frac{1}{2}(M-\Delta m)(v+\Delta v)^2 + \frac{1}{2}\Delta m(v-u)^2$$

$$= \underbrace{\frac{1}{2}Mv^2 + Mv\Delta v}_{\text{rocket}} \underbrace{- \Delta mvu + \frac{1}{2}\Delta mu^2}_{\text{gas}}$$

$$(KE)_t = \frac{1}{2}Mv^2$$

$$(KE)_{t+\Delta t} - (KE)_t = (M\Delta v - \Delta mu)v + \frac{1}{2}\Delta m\, u^2 = \frac{1}{2}\Delta m\, u^2 = W$$

(By Work - Energy theorem)

Since $\left(\frac{Mdv}{dt} = \left(\frac{dm}{dt}\right)(|u|)\right) \Rightarrow \quad (M\Delta v - \Delta m\, u) = 0$

6.47 Hooke's law : $\frac{F}{A} = Y\frac{\Delta L}{L}$

where A is the surface area and L is length of the side of the cube. If k is spring or compression constant, then $F = k\ \Delta L$

$\therefore\ k = Y\frac{A}{L} = YL$

Initial KE = $2 \times \frac{1}{2}mv^2 = 5\times10^{-4}$ J

Final PE = $2\times\frac{1}{2}k(\Delta L)^2$

$$\therefore \quad \Delta L = \sqrt{\frac{KE}{k}} = \sqrt{\frac{KE}{YL}} = \sqrt{\frac{5\times10^{-4}}{2\times10^{11}\times 0.1}} = 1.58\times10^{-7}\text{m}$$

6.48 Let m, V, ρ_{He} denote respectively the mass, volume and density of helium baloon and ρ_{air} be density of air

Volume V of baloon displaces volume V of air.

So, $V\left(\rho_{air} - \rho_{He}\right)g = m\,a$ (1)

Integrating with respect to t,

$V\left(\rho_{air} - \rho_{He}\right)gt = m\,v$

$$\Rightarrow \frac{1}{2}mv^2 = \frac{1}{2}m\frac{V^2}{m^2}\left(\rho_{air} - \rho_{He}\right)^2 g^2t^2 = \frac{1}{2m}V^2\left(\rho_{air} - \rho_{He}\right)^2 g^2t^2 \quad (2)$$

© NCERT not to be republished

If the baloon rises to a height h, from $s = ut + \frac{1}{2}at^2$,

$$we\,get\;\; h = \frac{1}{2}at^2 = \frac{1}{2}\frac{V(\rho_{air} - \rho_{he})}{m}gt^2 \qquad (3)$$

From Eqs. (3) and (2),

$$\frac{1}{2}mv^2 = \left[V(\rho_a - \rho_{He})g\right]\left[\frac{1}{2m}V(\rho_a - \rho_{He})gt^2\right]$$

$$= V(\rho_a - \rho_{He})gh$$

Rearranging the terms,

$$\Rightarrow \frac{1}{2}mv^2 + V\rho_{He}gh = V\rho_{air}hg$$

$$\Rightarrow KE_{baloon} + PE_{baloon} = \text{change in } PE\,of\;air.$$

So, as the baloon goes up, an equal volume of air comes down, increase in PE and KE of the baloon is at the cost of PE of air [which comes down].

Chapter 7

7.1 (d)

7.2 (c)

7.3 The initial velocity is $\mathbf{v}_i = v\hat{\mathbf{e}}_y$ and, after reflection from the wall, the final velocity is $\mathbf{v}_f = -v\hat{\mathbf{e}}_y$. The trajectory is described as $\mathbf{r} = y\hat{\mathbf{e}}_y + a\hat{\mathbf{e}}_z$. Hence the change in angular momentum is $\mathbf{r} \times m(\mathbf{v}_f - \mathbf{v}_i) = 2mva\hat{\mathbf{e}}_x$. Hence the answer is (b).

7.4 (d)

7.5 (b)

7.6 (c)

7.7 When b $\to$0, the density becomes uniform and hence the centre of mass is at x = 0.5. Only option (a) tends to 0.5 as b $\to$ 0.

7.8 (b) ω

7.9 (a), (c)

7.10 (a), (d)

7.11 All are true.

© NCERT not to be republished

7.12 (a) False, it is along $\hat{\mathbf{k}}$.

(b) True

(c) True

(d) False, there is no sense in adding torques about 2 different axes.

7.13 (a) False, perpendicular axis theorem is applicable only to a lamina.

(b) True

(c) False, z and z" are not parallel axes.

(d) True.

7.14 When the vertical height of the object is very small as compared to earth's radius, we call the object small, otherwise it is extended.

(a) Building and pond are small objects.

(b) A deep lake and a mountain are examples of extended objects.

7.15 $I = \sum m_i r_i^2$. All the mass in a cylinder lies at distance R from the axis of symmetry but most of the mass of a solid sphere lies at a smaller distance than R.

7.16 Positive slope indicates anticlockwise rotation which is traditionally taken as positive.

7.17 (a) ii, (b) iii, (c) i, (d) iv

7.18 (a) iii, (b) iv (c) ii (d) i.

7.19 No. Given $\sum_i \mathbf{F}_i \neq 0$

The sum of torques about a certain point '0

$$\sum_i \mathbf{r}_i \times \mathbf{F}_i = 0$$

The sum of torques about any other point O′,

$$\sum_i (\mathbf{r}_i - \mathbf{a}) \times \mathbf{F}_i = \sum_i \mathbf{r}_i \times \mathbf{F}_i - \mathbf{a} \times \sum_i F_i$$

Here, the second term need not vanish.

7.20 The centripetal acceleration in a wheel arise due to the internal elastic forces which in pairs cancel each other; being part of a symmetrical system.

© NCERT not to be republished

In a half wheel the distribution of mass about its centre of mass (axis of rotation) is not symmetrical. Therefore, the direction of angular momentum does not coincide with the direction of angular velocity and hence an external torque is required to maintain rotation.

7.21 No. A force can produce torque only along a direction normal to itself as $\boldsymbol{\tau} = \mathbf{r} \times \mathbf{f}$. So, when the door is in the *xy*-plane, the torque produced by gravity can only be along $\pm z$ direction, never about an axis passing through y direction.

7.22 Let the C.M. be 'b'. Then, $\dfrac{(n-1)mb + ma}{mn} = 0 \Rightarrow b = -\dfrac{1}{n-1}a$

7.23 (a) Surface density $\sigma = \dfrac{2M}{\pi a^2}$

$$\bar{x} = \frac{\int x dm}{\int dm} = \frac{\int_{r=0}^{a}\int_{\theta=0}^{\pi} r\cos\theta\,\sigma r dr d\theta}{\int_{r=0}^{a}\int_{\theta=0}^{\pi} \sigma r dr d\theta}$$

$$= \frac{\int_0^a r^2 dr \,\sin\theta\Big|_0^{\pi}}{\int_0^a r dr \int_0^{\pi} d\theta} = 0$$

$$\bar{y} = \frac{\int y dm}{\int dm} = \frac{\int_{\theta=0}^{\pi}\int_{r=0}^{a} r\sin\theta\,\sigma r dr d\theta}{\int_{r=0}^{a}\int_{\theta=0}^{\pi} \sigma r dr d\theta}$$

$$= \frac{\int_0^a r^2 dr \int_{\theta=0}^{\pi} \sin\theta d\theta}{\int_0^a r dr \int_0^{\pi} d\theta} = \frac{a^3}{3}\frac{[-\cos\theta]_0^{\pi}}{(a^2/2)\pi} = \frac{a}{3}\frac{4}{\pi} = \frac{4a}{3\pi}.$$

(b) Same procedure, as in (a) except θ goes from 0 to $\pi/2$ and

$$\sigma = \frac{4M}{\pi a^2}.$$

7.24 (a) Yes, because there is no net external torque on the system. External forces, gravitation and normal reaction, act through the axis of rotation, hence produce no torque.

(b) By angular momentum conservation

$$I\omega = I_1\omega_1 + I_2\omega_2$$

$$\therefore \omega = \frac{I_1\omega_1 + I_2\omega_2}{I_1 + I_2}$$

© NCERT not to be republished

(c) $K_f = \frac{1}{2}(I_1 + I_2)\frac{(I_1\omega_1 + I_2\omega_2)^2}{(I_1 + I_2)^2} = \frac{1}{2}\frac{(I_1\omega_1 + I_2\omega_2)^2}{I_1 + I_2}$

$K_i = \frac{1}{2}(I_1\omega_1^2 + I_2\omega_2^2)$

$\Delta K = K_f - K_i = -\frac{I_1 I_2}{2(I_1 + I_2)}(\omega_1 - \omega_2)^2$

(d) The loss in kinetic energy is due to the work against the friction between the two discs.

7.25 (a) Zero (b) Decreases (c) Increases (d) Friction (e) $v_{cm} = R\omega$.

(f) Acceleration produced in centre of mass due to friction:

$$a_{cm} = \frac{F}{m} = \frac{\mu_k mg}{m} = \mu_k g.$$

Angular acceleration produced by the torque due to friction,

$$\alpha = \frac{\tau}{I} = \frac{\mu_k mgR}{I}$$

$$\therefore v_{cm} = u_{cm} + a_{cm}t \Rightarrow v_{cm} = \mu_k gt$$

$$\text{and } \omega = \omega_o + \alpha t \Rightarrow \omega = \omega_o - \frac{\mu_k mgR}{I}t$$

For rolling without slipping,

$$\frac{v_{cm}}{R} = \omega_o - \frac{\mu_K mgR}{I}t$$

$$\frac{\mu_K gt}{R} = \omega_O - \frac{\mu_K mgR}{I}t$$

$$t = \frac{R\omega_o}{\mu_k g\left(1 + \frac{mR^2}{I}\right)}$$

7.26 (a)

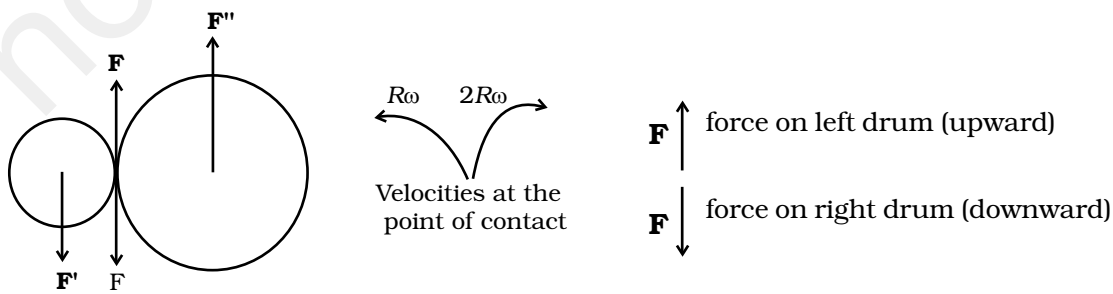

(b)

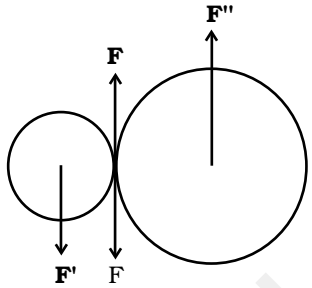

$F' = F = F''$ where F and F'' and external forces through support.

$F_{net} = 0$

External torque = $F \times 3R$, anticlockwise.

(c) Let ω_1 and ω_2 be final angular velocities (anticlockwise and clockwise respectively)

Finally there will be no friction.

Hence, $R\,\omega_1 = 2\,R\,\omega_2 \Rightarrow \dfrac{\omega_1}{\omega_2} = 2$

7.27 (i) Area of square = area of rectangle $\Rightarrow c^2 = ab$

$$\frac{I_{xR}}{I_{xS}} \times \frac{I_{yR}}{I_{yS}} = \frac{b^2}{c^2} \times \frac{a^2}{c^2} = \left(\frac{ab}{c^2}\right)^2 = 1$$

(i) and (ii) $\dfrac{I_{yR}}{I_{yS}} > \dfrac{I_{xR}}{I_{xS}} \Rightarrow \dfrac{I_{yR}}{I_{yS}} > 1$

and $\dfrac{I_{xR}}{I_{xS}} < 1$.

(iii) $I_{zr} - I_{ZS} \propto (a^2 + b^2 - 2c^2)$

$$= a^2 + b^2 - 2ab > 0$$

$\therefore (I_{zR} - I_{zS}) > 0$

$\therefore \dfrac{I_{zR}}{I_{zS}} > 1.$

7.28

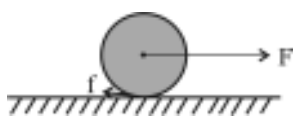

Let the accelaration of the centre of mass of disc be 'a', then

$Ma = F\text{-}f$ (1)

The angular accelaration of the disc is $\alpha = a/R$. (if there is no sliding).

Then

$\left(\dfrac{1}{2}MR^2\right)\alpha = Rf$ (2)

$\Rightarrow Ma = 2f$

Thus, $f = F/3$. Since there is no sliding,

$\Rightarrow f \le \mu mg$

$\Rightarrow F \le 3\mu Mg.$

© NCERT not to be republished

Chapter 8

8.1 (d)

8.2 (c)

8.3 (a)

8.4 (c)

8.5 (b)

8.6 (d)

8.7 (d)

8.8 (c)

8.9 (a), (c)

8.10 (a), (c)

8.11 (a), (c), (d)

8.12 (c), (d)

8.13 (c), (d)

8.14 (a), (c), (d)

8.15 (a), (c)

8.16 (d)

8.17 Molecules experience the vertically downward force due to gravity just like an apple falling from a tree. Due to thermal motion, which is random, their velocity is not in the vertical direction. The downward force of gravity causes the density of air in the atmosphere close to earth higher than the density as we go up.

8.18 Central force; gravitational force of a point mass, electrostatic force due to a point charge.

Non-central force: spin-dependent nuclear forces, magnetic force between two current carrying loops.

8.19

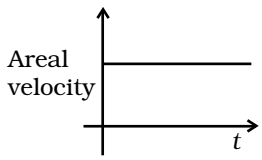

8.20 It is normal to the plane containing the earth and the sun as areal velocity

$$\frac{\Delta \mathbf{A}}{\Delta t} = \frac{1}{2}\mathbf{r} \times \mathbf{v}\Delta t.$$

© NCERT not to be republished

8.21 It remains same as the gravitational force is independent of the medium separating the masses.

8.22 Yes, a body will always have mass but the gravitational force on it can be zero; for example, when it is kept at the centre of the earth.

8.23 No.

8.24 Yes, if the size of the spaceship is large enough for him to detect the variation in g.

8.25

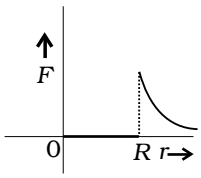

8.26 At perihelion because the earth has to cover greater linear distance to keep the areal velocity constant.

8.27 (a) 90° (b) 0°

8.28 Every day the earth advances in the orbit by approximately 1°. Then, it will have to rotate by 361° (which we define as 1 day) to have sun at zenith point again. Since 361° corresponds to 24 hours; extra 1° corresponds to approximately 4 minute [3 min 59 seconds].

8.29

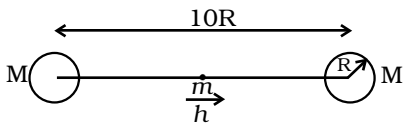

Consider moving the mass at the middle by a small amount h to the right. Then the forces on it are: $\frac{GMm}{(R-h)^2}$ to the right and $\frac{GMm}{(R+h)^2}$ to the left. The first is larger than the second. Hence the net force will also be towards the right. Hence the equilibrium is unstable.

8.30

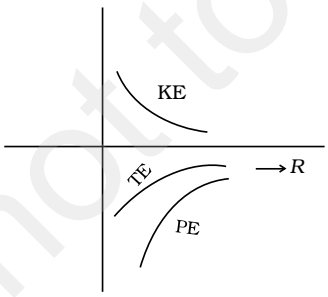

8.31 The trajectory of a particle under gravitational force of the earth will be a conic section (for motion outside the earth) with the centre of the earth as a focus. Only (c) meets this requirement.

© NCERT not to be republished

8.32 $mgR/2$.

8.33 Only the horizontal component (i.e. along the line joining m and O) will survive. The horizontal component of the force on any point on the ring changes by a factor:

$$\left[\frac{2r}{(4r^2+r^2)^{3/2}}\right] \quad \left[\frac{\mu}{(r^2+r^2)^{3/2}}\right]$$

$$=\frac{4\sqrt{2}}{5\sqrt{5}}.$$

8.34 As r increases:

$$U\left(=-\frac{GMm}{r}\right) \text{ increases.}$$

$$v_c\left(=\sqrt{\frac{GM}{r}}\right) \text{ decreases.}$$

$$\omega\left(=\frac{v_c}{r}\times\frac{1}{r^{3/2}}\right) \text{decreases.}$$

K decreases because v increases.

E increases because $|U| = 2K$ and $U < O$

l increases because $mvr \propto \sqrt{r}$.

8.35

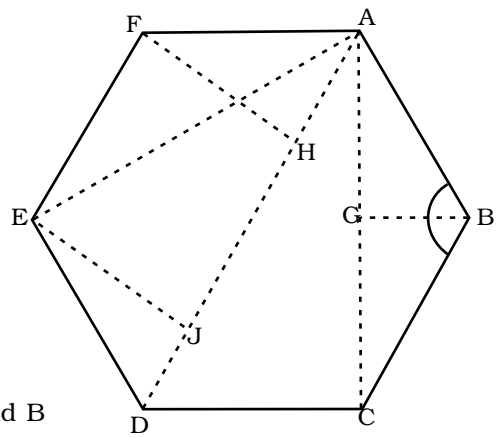

AB = C

$$(AC) = 2\ AG = 2.l.\frac{\sqrt{3}}{2} = \sqrt{3}l$$

AD = AH + HJ + JD

$$=\frac{l}{2}+l+\frac{l}{2}$$

$$= 2l.$$

$$AE = AC = \sqrt{3}l, \quad AF = l$$

Force along AD due to m at F and B

$$=Gm^2\left[\frac{1}{l^2}\right]\frac{1}{2}+Gm^2\left[\frac{1}{l^2}\right]\frac{1}{2}=\frac{Gm^2}{l^2}$$

Force along AD due to masses at E and C

$$=Gm^2\frac{1}{3l^2}\cos(30^\circ)+\frac{Gm^2}{3l^2}\cos(30^\circ)$$

© NCERT not to be republished

$$= \frac{Gm^2}{3l^2}\sqrt{3} = \frac{Gm^2}{\sqrt{3}l^2}.$$

Force due to mass M at D

$$= \frac{Gm^2}{4l^2}.$$

$$\therefore \text{Total Force} = \frac{Gm^2}{l^2}\left[1 + \frac{1}{\sqrt{3}} + \frac{1}{4}\right].$$

8.36 (a) $r = \left(\frac{GMT^2}{4\pi^2}\right)^{1/3}$

$$\therefore h = \left(\frac{GMT^2}{4\pi^2}\right)^{1/3} - R$$

$$= 4.23\text{x}10^7 - 6.4\text{x}10^6$$

$$= 3.59\times10^7\text{m}.$$

(b)

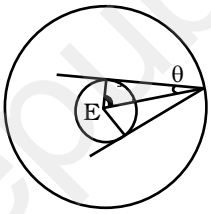

$\theta = cos^{-1}\left(\frac{R}{R+h}\right)$

$$= cos^{-1}\left(\frac{1}{1+h/r}\right)$$

$$= cos^{-1}\left(\frac{1}{1+5.61}\right)$$

$$= 81^\circ 18'$$

$\therefore 2\theta = 162^\circ 36'$

$\frac{360^\circ}{2\theta} \approx 2.21$; Hence minimum number = 3.

8.37 Angular momentem and areal velocity are constant as earth orbits the sun.

At perigee $r_p^2\omega_p = r_a^2\omega_a$ at apogee.

If 'a' is the semi-major axis of earth's orbit, then $r_p = a(1-e)$ and $r_a = a(1+e)$.

$$\therefore \frac{\omega_p}{\omega_a} = \left(\frac{1+e}{1-e}\right)^2, \quad e = 0.0167$$

$$\therefore \frac{\omega_p}{\omega_a} = 1.0691$$

© NCERT not to be republished

Let ω be angular speed which is geometric mean of ω_p and ω_a and corresponds to mean solar day,

$$\therefore \left(\frac{\omega_p}{\omega}\right)\left(\frac{\omega}{\omega_a}\right) = 1.0691$$

$$\therefore \frac{\omega_p}{\omega} = \frac{\omega}{\omega_a} = 1.034.$$

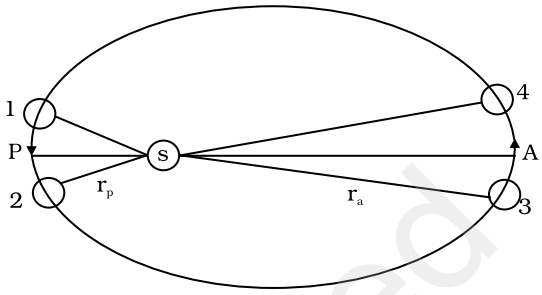

If ω corresponds to 1° per day (mean angular speed), then $\omega_p = 1.034^\circ$ per day and $\omega_a = 0.967^\circ$ per day. Since 361° = 14hrs: mean solar day, we get 361.034° which corresponds to 24 hrs 8.14″ (8.1″ longer) and 360.967° corresponds to 23 hrs 59 min 52″ (7.9″ smaller).

This does not explain the actual variation of the length of the day during the year.

8.38 $r_a = a(1+e) = 6R$

$r_p = a(1-e) = 2R \quad \Rightarrow e = \frac{1}{2}$

Conservation of angular momentum:

angular momentum at perigee = angular momentum at apogee

$$\therefore mv_p r_p = mv_a r_a$$

$$\therefore \frac{v_a}{v_p} = \frac{1}{3}.$$

Conservation of Energy:

Energy at perigee = Energy at apogee

$$\frac{1}{2}mv_p^2 - \frac{GMm}{r_p} = \frac{1}{2}mv_a^2 - \frac{GMm}{r_a}$$

$$\therefore v_p^2\left(1-\frac{1}{9}\right) = -2GM\left[\frac{1}{r_a}-\frac{1}{r_p}\right] = 2GM\left[\frac{1}{r_a}-\frac{1}{r_p}\right]$$

$$v_p = \frac{2GM\left[\frac{1}{r_p}-\frac{1}{r_a}\right]^{1/2}}{\left[1-\left(v_a/v_p\right)\right]^2} = \left[\frac{\frac{2GM}{R}\left[\frac{1}{2}-\frac{1}{6}\right]}{\left(1-\frac{1}{9}\right)}\right]^{1/2}$$

© NCERT not to be republished

$$= \left(\frac{2/3}{8/9}\frac{GM}{R}\right)^{1/2} = \sqrt{\frac{3}{4}\frac{GM}{R}} = 6.85\text{km/s}$$

$v_p = 6.85\text{km/s}$, $v_a = 2.28\text{km/s}$.

For $r = 6R$, $v_c = \sqrt{\frac{GM}{6R}} = 3.23\text{km/s}$.

Hence to transfer to a circular orbit at apogee, we have to boost the velocity by Δ = (3.23 – 2.28) = 0.95 km/s. This can be done by suitably firing rockets from the satellite.

Chapter 9

9.1 (b)

9.2 (d)

9.3 (d)

9.4 (c)

9.5 (b)

9.6 (a)

9.7 (c)

9.8 (d)

9.9 (c), (d)

9.10 (a), (d)

9.11 (b), (d)

9.12 (a), (d)

9.13 (a), (d)

9.14 Steel

9.15 No

9.16 Copper

9.17 Infinite

9.18 Infinite

© NCERT not to be republished

9.19 Let Y be the Young's modulus of the material. Then

$$Y = \frac{f/\pi r^2}{l/L}$$

Let the increase in length of the second wire be l'. Then

$$\frac{\frac{2f}{4\pi r^2}}{l'/2L} = Y$$

$$\text{Or, } l' = \frac{1}{Y}\frac{2f}{4\pi r^2}2L = \frac{l}{L}\frac{\pi r^2}{f} \times \frac{2f}{4\pi r^2}2L = l$$

9.20 Because of the increase in temperature the increase in length per unit length of the rod is

$$\frac{\Delta l}{l_0} = \alpha \Delta T = 10^{-5} \times 2 \times 10^{-2} = 2 \times 10^{-3}$$

Let the compressive tension on the rod be T and the cross sectional area be a, then

$$\frac{T/a}{\Delta l/l_0} = Y$$

$$\therefore T = Y\frac{\Delta l}{l_o} \times a = 2 \times 10^{11} \times 2 \times 10^{-3} \times 10^{-4}$$

$$= 4 \times 10^4 \text{ N}$$

9.21 Let the depth be h, then the pressure is

$$P = \rho gh = 10^3 \times 9.8 \times h$$

$$\text{Now } \left|\frac{P}{\Delta V/V}\right| = B$$

$$\therefore P = B\frac{\Delta V}{V} = 9.8 \times 10^8 \times 0.1 \times 10^{-2}$$

$$\therefore h = \frac{9.8 \times 10^8 \times 0.1 \times 10^{-2}}{9.8 \times 10^3} = 10^2 \text{ m}$$

9.22 Let the increase in length be Δl, then

$$\frac{800}{(\pi \times 25 \times 10^{-6})/(\Delta l/9.1)} = 2 \times 10^{11}$$

$$\therefore \Delta l = \frac{9.1 \times 800}{\pi \times 25 \times 10^{-6} \times 2 \times 10^{11}} \text{ m}$$

$$\simeq 0.5 \times 10^{-3} \text{ m}$$

© NCERT not to be republished

9.23 As the ivory ball is more elastic than the wet-clay ball, it will tend to retain its shape instantaneously after the collision. Hence, there will be a large energy and momentum transfer compared to the wet clay ball. Thus, the ivory ball will rise higher after the collision.

9.24

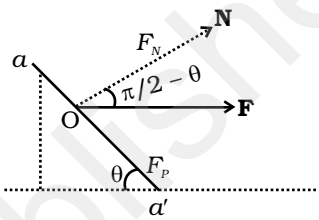

Let the cross sectional area of the bar be *A*. Consider the equilibrium of the plane aa'. A force **F** must be acting on this plane making an angle $\frac{\pi}{2}-\theta$ with the normal ON. Resolving **F** into components, along the plane and normal to the plane

$$F_P = F\cos\theta$$

$$F_N = F\sin\theta$$

Let the area of the face aa' be A', then

$$\frac{A}{A'} = \sin\theta$$

$$\therefore A' = \frac{A}{\sin\theta}$$

The tensile stress $T = \frac{F\sin\theta}{A'} = \frac{F}{A}\sin^2\theta$ and the shearing stress $Z = \frac{F\cos\theta}{A'} = \frac{F}{A}\cos\theta\,\sin\theta = \frac{F\,sin2\theta}{2A}$. Maximum tensile stress is when $\theta = \pi/2$ and maximum shearing stress when $2\theta = \pi/2$ or $\theta = \pi/4$.

9.25 (a) Consider an element *dx* at a distance *x* from the load ($x = 0$). If *T (x)* and *T (x + dx)* are tensions on the two cross sections a distance d*x* apart, then

$$T(x+dx) - T(x) = \mu g dx \text{ (where } \mu \text{ is the mass/length)}$$

$$\frac{dT}{dx}dx = \mu g dx$$

$$\Rightarrow T(x) = \mu g x + C$$

$$At\ x = 0, T(0) = Mg \Rightarrow C = Mg$$

$$\therefore T(x) = \mu g x + Mg$$

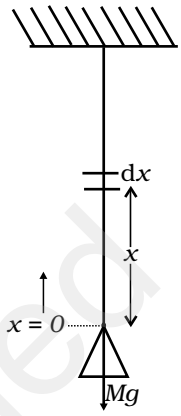

Let the length d*x* at *x* increase by d*r*, then

$$\frac{T(x)/A}{dr/dx} = Y$$

$$\text{or, } \frac{dr}{dx} = \frac{1}{YA}T(x)$$

$$\Rightarrow r = \frac{1}{YA}\int_0^L (\mu gx + Mg)dx$$

$$= \frac{1}{YA}\left[\frac{\mu gx^2}{2} + Mgx\right]_0^L$$

$$= \frac{1}{YA}\left[\frac{mgl}{2} + MgL\right]$$

(m is the mass of the wire)

$$A = \pi \times (10^{-3})^2 \text{m}^2, \; Y = 200 \times 10^9 \text{Nm}^{-2}$$

$$m = \pi \times (10^{-3})^2 \times 10 \times 7860\text{kg}$$

$$\therefore r = \frac{1}{2 \times 10^{11} \times \pi \times 10^{-6}}\left[\frac{\pi \times 786 \times 10^{-7} \times 10 \times 10}{2} + 25 \times 10 \times 10\right]$$

$$= [196.5\times10^{-6} + 3.98\times10^{-3}] \sim 4\times10^{-3}\text{m}$$

(b) The maximum tension would be at x = L.

$$T = \mu gL + Mg = (m+M)g$$

The yield force

$$= 250 \times 10^6 \times \pi \times (10^{-3})^2 = 250 \times \pi \, N$$

At yield

$$(m + M)g = 250 \times \pi$$

$$m = \pi \times (10^{-3})^2 \times 10 \times 7860 \;\; << M \;\; \therefore Mg \sim 250 \times \pi$$

$$\text{Hence, } M = \frac{250 \times \pi}{10} = 25 \times \pi \sim 75\text{kg}.$$

9.26

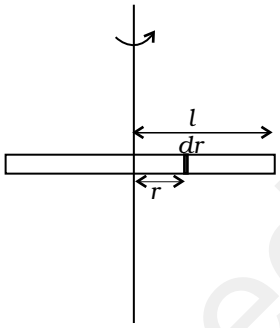

Consider an element at r of width dr. Let $T(r)$ and $T(r+dr)$ be the tensions at the two edges.

$-T(r+dr) + T(r) = \mu\omega^2 r dr$ where μ is the mass/length

$$-\frac{dT}{dr}dr = \mu\omega^2 r dr$$

© NCERT not to be republished

$At \;\; r = l \qquad T = 0$

$$\Rightarrow C = \frac{\mu\omega^2 l^2}{2}$$

$$\therefore T(r) = \frac{\mu\omega^2}{2}(l^2 - r^2)$$

Let the increase in length of the element dr be d (δ)

$$Y = \frac{(\mu\omega^2/2)(l^2 - r^2)/A}{\frac{d(\delta)}{dr}}$$

$$\therefore \frac{d(\delta)}{dr} = \frac{1}{YA}\frac{\mu\omega^2}{2}(l^2 - r^2)$$

$$\therefore d(\delta) = \frac{1}{YA}\frac{\mu\omega^2}{2}(l^2 - r^2)dr$$

$$\therefore \delta = \frac{1}{YA}\frac{\mu\omega^2}{2}\int_0^l (l^2 - r^2)dr$$

$$= \frac{1}{YA}\frac{\mu\omega^2}{2}\left[l^3 - \frac{l^3}{3}\right] = \frac{1}{3YA}\mu\omega^2 l^3 = \frac{1}{3YA}\mu\omega^2 l^2$$

The total change in length is $2\delta = \frac{2}{3YA}\mu\omega^2 l^2$

9.27

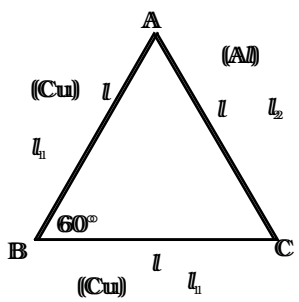

Let l_1 = AB, l_2 = AC, l_3 = BC

$$\cos\theta = \frac{l_3^2 + l_1^2 - l_2^2}{2l_3 l_1}$$

Or, $2l_3 l_1 \cos\theta = l_3^2 + l_1^2 - l_2^2$

Differenciating

$$2(l_3 dl_1 + l_1 dl_3)\cos\theta - 2l_1 l_3 \sin\theta d\theta$$

$$= 2l_3 dl_3 + 2l_1 dl_3 + 2l_1\alpha_1 - 2l_2\alpha_2$$

Now, $dl_1 = l_1\alpha_1\Delta t$

$dl_2 = l_2\alpha_1\Delta t$

$dl_3 = l_3\alpha_2\Delta t$

and $l_1 = l_2 = l_3 = l$

$$(l^2\alpha_1\Delta t + l^2\alpha_1\Delta t)\cos\theta + l^2\sin\theta d\theta = l^2\alpha_1\Delta t + l^2\alpha_1\Delta t - l^2\alpha_2\Delta t$$

$$\sin\theta\, d\theta = 2\alpha_1\Delta t(1 - \cos\theta) - \alpha_2\Delta t$$

Putting $\theta = 60^o$

© NCERT not to be republished

$$d\theta\frac{\sqrt{3}}{2} = 2\alpha_1\Delta t \times (1/2) - \alpha_2\Delta t$$

$$= (\alpha_1 - \alpha_2)\Delta t$$

Or, $d\theta = \dfrac{2(\alpha_1 - \alpha_2)\Delta t}{\sqrt{3}}$

9.28

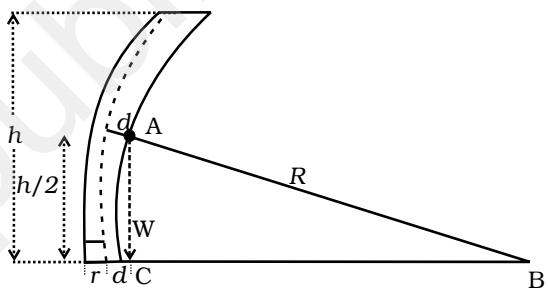

When the tree is about to buckle

$$Wd = \frac{Y\pi r^4}{4R}$$

If $R \gg h$, then the centre of gravity is at a height $l \simeq \frac{1}{2}h$ from the ground.

From Δ ABC

$$R^2 \simeq (R-d)^2 + \left(\frac{1}{2}h\right)^2$$

If $d \ll R$

$$R^2 \simeq R^2 - 2Rd + \frac{1}{4}h^2$$

$$\therefore d = \frac{h^2}{8R}$$

If w_0 is the weight/volume

$$\frac{Y\pi r^4}{4R} = w_0(\pi r^2 h)\frac{h^2}{8R}$$

$$\Rightarrow h \simeq \left(\frac{2Y}{w_o}\right)^{1/3} r^{2/3}$$

9.29

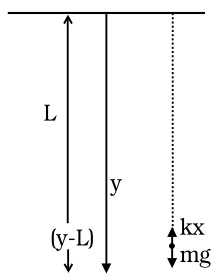

(a) Till the stone drops through a length L it will be in free fall. After that the elasticity of the string will force it to a SHM. Let the stone come to rest instantaneously at y.

The loss in P.E. of the stone is the P.E. stored in the stretched string.

$$mgy = \frac{1}{2}k(y-L)^2$$

Or, $mgy = \dfrac{1}{2}ky^2 - kyL + \dfrac{1}{2}kL^2$

Or, $\dfrac{1}{2}ky^2 - (kL + mg)y + \dfrac{1}{2}kL^2 = 0$

$$y = \frac{(kL+mg) \pm \sqrt{(kL+mg)^2 - k^2L^2}}{k}$$

$$= \frac{(kL + mg) \pm \sqrt{2mgkL + m^2g^2}}{k}$$

Retain the positive sign.

$$\therefore y = \frac{(kL + mg) + \sqrt{2mgkL + m^2g^2}}{k}$$

(b) The maximum velocity is attained when the body passes, through the "equilibrium, position" i.e. when the instantaneous acceleration is zero. That is $mg - kx = 0$ where x is the extension from L:

$$\Rightarrow \; mg = kx$$

Let the velecity be v. Then

$$\frac{1}{2}mv^2 + \frac{1}{2}kx^2 = mg(L + x)$$

$$\frac{1}{2}mv^2 = mg(L + x) - \frac{1}{2}kx^2$$

Now $mg = kx$

$$x = \frac{mg}{k}$$

$$\therefore \frac{1}{2}mv^2 = mg\left(L + \frac{mg}{k}\right) - \frac{1}{2}k\frac{m^2g^2}{k^2}$$

$$= mgL + \frac{m^2g^2}{k} - \frac{1}{2}\frac{m^2g^2}{k}$$

$$\frac{1}{2}mv^2 = mgL + \frac{1}{2}\frac{m^2g^2}{k}$$

$$\therefore v^2 = 2gL + mg^2/k$$

$$v = (2gL + mg^2/k)^{1/2}$$

(c) Consider the particle at an instantaneous position y. Then

$$\frac{md^2y}{dt^2} = mg - k(y - L)$$

$$\Rightarrow \frac{d^2y}{dt^2} + \frac{k}{m}(y - L) - g = 0$$

Make a transformation of variables: $z = \frac{k}{m}(y - L) - g$

© NCERT not to be republished

Then $\frac{d^2z}{dt^2} + \frac{k}{m}z = 0$

$\therefore z = A\cos(\omega t + \phi)$ where $\omega = \sqrt{\frac{k}{m}}$

$\Rightarrow y = \left(L + \frac{m}{k}g\right) + A'\cos(\omega t + \phi)$

Thus the stone performs SHM with angular frequency ω about the point

$y_0 = L + \frac{m}{k}g$

Chapter 10

10.1 (c)

10.2 (d)

10.3 (b)

10.4 (a)

10.5 (c)

10.6 (a), (d)

10.7 (c), (d)

10.8 (a), (b)

10.9 (c), (d)

10.10 (b), (c)

10.11 No.

10.12 No.

10.13 Let the volume of the iceberg be V. The weight of the iceberg is $\rho_i Vg$. If x is the fraction submerged, then the volume of water displaced is xV. The buoyant force is $\rho_w xVg$ where ρ_w is the density of water.

$\rho_i Vg = \rho_w xVg$

$\therefore x = \frac{\rho_i}{\rho_w} = 0.917$

10.14

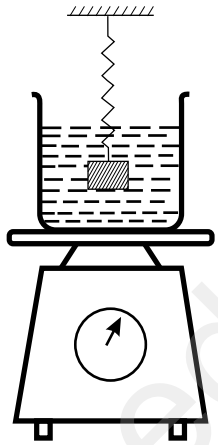

Let x be the compression on the spring. As the block is in equilibrium

$Mg - (kx + \rho_w Vg) = 0$

© NCERT not to be republished

where ρ_w is the density of water and V is the volume of the block. The reading in the pan is the force applied by the water on the pan i.e.,

$m_{vessel} + m_{water} + \rho_w Vg.$

Since the scale has been adjusted to zero without the block, the new reading is $\rho_w Vg$.

10.15 Let the density of water be ρ_w.

Then $\rho a L^3 + \rho L^3 g = \rho_w x L^3 (g + a)$

$$\therefore x = \frac{\rho}{\rho_w}$$

Thus, the fraction of the block submerged is independent of any acceleration, whether gravity or elevator.

10.16 The height to which the sap will rise is

$$h = \frac{2T\cos 0°}{\rho g r} = \frac{2(7.2\times10^{-2})}{10^3\times9.8\times2.5\times10^{-5}} \simeq 0.6\text{m}$$

This is the maximum height to which the sap can rise due to surface tension. Since many trees have heights much more than this, capillary action alone cannot account for the rise of water in all trees.

10.17

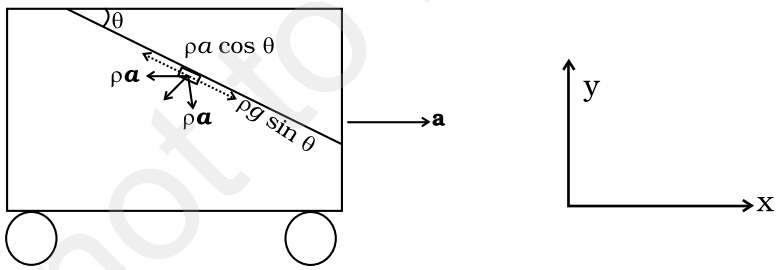

If the tanker acclerates in the positive x direction, then the water will bulge at the back of the tanker. The free surface will be such that the tangential force on any fluid parcel is zero.

Consider a parcel at the surface, of unit volume. The forces on the fluid are

$-\rho g\,\hat{\mathbf{y}}$ and $-\rho a\,\hat{\mathbf{x}}$

© NCERT not to be republished

The component of the weight along the surface is $\rho g \sin\theta$

The component of the acceleration force along the surface is $\rho a \cos\theta$

$\therefore \rho g \sin\theta = \rho a \cos\theta$

Hence, $\tan\theta = a/g$

10.18 Let v_1 and v_2 be the volume of the droplets and v of the resulting drop.

Then $v = v_1 + v_2$

$$\Rightarrow r^3 = r_1^3 + r_2^3 = (0.001 + 0.008)\,\text{cm}^3 = 0.009\,\text{cm}^3$$

$$\therefore r \simeq 0.21\,\text{cm}$$

$$\therefore \Delta U = 4\pi T\left(r^2 - \left(r_1^2 + r_2^2\right)\right)$$

$$= 4\pi \times 435.5 \times 10^{-3}\ (0.21^2 - 0.05) \times 10^{-4}\,\text{J}$$

$$\simeq -32 \times 10^{-7}\,\text{J}$$

10.19 $R^3 = Nr^3$

$$\Rightarrow r = \frac{R}{N^{1/3}}$$

$$\Delta U = 4\pi T(R^2 - Nr^2)$$

Suppose all this energy is released at the cost of lowering the temperature. If s is the specific heat then the change in temperature would be,

$$\Delta\theta = \frac{\Delta U}{ms} = \frac{4\pi T(R^2 - Nr^2)}{\frac{4}{3}\pi R^3 \rho s}, \text{where } \rho \text{ is the density.}$$

$$\therefore \Delta\theta = \frac{3T}{\rho s}\left(\frac{1}{R} - \frac{r^2}{R^3}N\right)$$

$$= \frac{3T}{\rho s}\left(\frac{1}{R} - \frac{r^2 R^3}{R^3 r^3}\right) = \frac{3T}{\rho s}\left(\frac{1}{R} - \frac{1}{r}\right)$$

10.20 The drop will evaporate if the water pressure is more than the vapour pressure. The membrane pressure (water)

$$p = \frac{2T}{r} = 2.33 \times 10^3\,\text{Pa}$$

$$\therefore r = \frac{2T}{p} = \frac{2(7.28 \times 10^{-2})}{2.33 \times 10^3} = 6.25 \times 10^{-5}\,\text{m}$$

© NCERT not to be republished

10.21

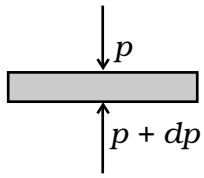

(a) Consider a horizontal parcel of air with cross section A and height dh. Let the pressure on the top surface and bottom surface be p and $p+dp$. If the parcel is in equilibrium, then the net upward force must be balanced by the weight.

i.e. $(p+dp)A - pA = -PgAdh$

$\Rightarrow dp = -\rho g dh.$

(b) Let the density of air on the earth's surface be ρ_o, then

$$\frac{p}{p_o} = \frac{\rho}{\rho_o}$$

$$\Rightarrow \rho = \frac{\rho_o}{p_o} p$$

$$\therefore dp = -\frac{\rho_o g}{p_o} p dh$$

$$\Rightarrow \frac{dp}{p} = -\frac{\rho_o g}{p_o} dh$$

$$\Rightarrow \int_{p_o}^{p} \frac{dp}{p} = -\frac{\rho_o g}{p_o} \int_{o}^{h} dh$$

$$\Rightarrow \ln \frac{p}{p_o} = -\frac{\rho_o g}{p_o} h$$

$$\Rightarrow p = p_o \exp\left(-\frac{\rho_o g}{p_o} h\right)$$

(c) $$\ln \frac{1}{10} = -\frac{\rho_o g}{p_o} h_o$$

$$\therefore h_o = -\frac{p_o}{\rho_o g} \ln \frac{1}{10}$$

$$= \frac{p_o}{\rho_o g} \times 2.303$$

$$= \frac{1.013 \times 10^5}{1.29 \times 9.8} \times 2.303 = 0.16 \times 10^5 \text{m} = 16 \times 10^3 \text{m}$$

(d) The assumption $p \propto \rho$ is valid only for the isothermal case which is only valid for small distances.

© NCERT not to be republished

10.22 (a) 1 kg of water requires L_v k cal

$\therefore M_A$ kg of water requires $M_A L_v$ k cal

Since there are N_A molecules in M_A kg of water the energy required for 1 molecule to evaporate is

$$u = \frac{M_A L_v}{N_A} \text{J}$$

$$= \frac{18 \times \overset{90}{\cancel{540}} \times 4.2 \times 10^3}{\cancel{6} \times 10^{26}} \text{J}$$

$$= 90 \times 18 \times 4.2 \times 10^{-23} \text{J}$$

$$\simeq 6.8 \times 10^{-20} \text{J}$$

(b) Consider the water molecules to be points at a distance d from each other.

N_A molecules occupy $\frac{M_A}{\rho_w} l$

Thus, the volume around one molecule is $\frac{M_A}{N_A \rho_w} l$

The volume around one molecule is $d^3 = (M_A/N_A \rho_w)$

$$\therefore d = \left(\frac{M_A}{N_A \rho_w}\right)^{1/3} = \left(\frac{18}{6 \times 10^{26} \times 10^3}\right)^{1/3}$$

$$= (30 \times 10^{-30})^{1/3} \text{ m} \simeq 3.1 \times 10^{-10} \text{m}$$

(c) 1 kg of vapour occupies 1601×10^{-3} m^3.

$\therefore$ 18 kg of vapour occupies $18 \times 1601 \times 10^{-3}$ m^3

$\Rightarrow 6 \times 10^{26}$ molecules occupies $18 \times 1601 \times 10^{-3}$ m^3

$\therefore$ 1 molecule occupies $\frac{18 \times 1601 \times 10^{-3}}{6 \times 10^{26}}$ m^3

If d' is the inter molecular distance, then

$d'^3 = (3 \times 1601 \times 10^{-29})$m^3

$\therefore d' = (30 \times 1601)^{1/3} \times 10^{-10}$ m

$= 36.3 \times 10^{-10}$ m

© NCERT not to be republished

(d) $F(d'-d) = u \Rightarrow F = \dfrac{u}{d'-d} = \dfrac{6.8\times10^{-20}}{(36.3-3.1)\times10^{-10}} = 0.2048\times10^{-10}\,\text{N}$

(e) $F/d = \dfrac{0.2048\times10^{-10}}{3.1\times10^{-10}} = 0.066\,\text{N m}^{-1} = 6.6\times10^{-2}\,\text{N m}^{-1}$

10.23 Let the pressure inside the balloon be P_i and the outside pressure be P_o

$$P_i - P_o = \frac{2\gamma}{r}$$

Considering the air to be an ideal gas

$P_i V = n_i R T_i$ where V is the volume of the air inside the balloon, n_i is the number of moles inside and T_i is the temperature inside, and $P_o V = n_o R T_o$ where V is the volume of the air displaced and n_o is the number of moles displaced and T_o is the temperature outside.

$n_i = \dfrac{P_i V}{R T_i} = \dfrac{M_i}{M_A}$ where M_i is the mass of air inside and M_A is the molar mass of air and $n_o = \dfrac{P_o V}{R T_o} = \dfrac{M_o}{M_A}$ where M_o is the mass of air outside that has been displaced. If W is the load it can raise, then

$W + M_i g = M_o g$

$\Rightarrow W = M_o g - M_i g$

Air is 21% O_2 and 79% N_2

$\therefore$ Molar mass of air M_A = 0.21×32 + 0.79×28 = 28.84 g.

$$\Rightarrow W = \frac{M_A V}{R}\left(\frac{P_o}{T_o} - \frac{P_i}{T_i}\right) g$$

$$= \frac{0.02884\times\frac{4}{3}\pi\times8^3\times9.8}{8.314}\left(\frac{1.013\times10^5}{293} - \frac{1.013\times10^5}{333} - \frac{2\times5}{8\times313}\right)\text{N}$$

$$\simeq \frac{0.02884\times\frac{4}{3}\pi\times8^3}{8.314}\times1.013\times10^5\left(\frac{1}{293} - \frac{1}{333}\right)\times9.8\text{N}$$

= 3044.2 N.

© NCERT not to be republished

Chapter 11

11.1 (d)

11.2 (b)

11.3 (b)

11.4 (a)

11.5 (a)

11.6 (a)

11.7 (d)

Original volume $V_O = \frac{4}{3}\pi R^3$

Coeff of linear expansion = α

$\therefore$ Coeff of volume expansion $\simeq 3\alpha$

$\therefore \frac{1}{V}\frac{dV}{dT} = 3\alpha$

$\Rightarrow dV = 3V\alpha dT \simeq 4\pi R^3 \alpha \Delta T$

11.8 (c)

11.9 (b), (d)

11.10 (b)

11.11 (a), (d)

11.12 (b), (c), (d)

11.13 Diathermic

11.14 2 and 3 are wrong, 4th is correct.

11.15 Due to difference in conductivity, metals having high conductivity compared to wood. On touch with a finger, heat from the surrounding flows faster to the finger from metals and so one feels the heat. Similarly, when one touches a cold metal the heat from the finger flows away to the surroundings faster.

11.16 $-40^\circ C = -40^\circ F$

11.17

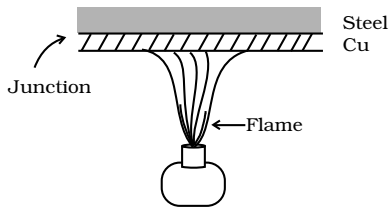

Since Cu has a high conductivity compard to steel, the junction of Cu and steel gets heated quickly but steel does not conduct as quickly, thereby allowing food inside to get heated uniformly.

© NCERT not to be republished

11.18 $I = \frac{1}{12} Ml^2$

$$I' = \frac{1}{12} M(l + \Delta l)^2 = \frac{1}{12} Ml^2 + \frac{1}{12} 2Ml\Delta l + \frac{1}{12} M(\Delta l)^2 \alpha$$

$$\approx I + \frac{1}{12} Ml^2 2\alpha\Delta T$$

$$= I + 2I\alpha\Delta T$$

$$\therefore \Delta I = 2\alpha I\Delta T$$

11.19

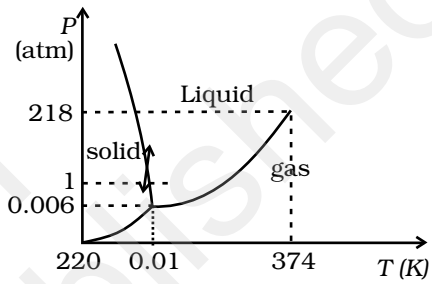

Refer to the P.T diagram of water and double headed arrow. Increasing pressure at 0°C and 1 atm takes ice into liquid state and decreasing pressure in liquid state at 0°C and 1 atm takes water to ice state.

When crushed ice is squeezed, some of it melts. filling up gap between ice flakes. Upon releasing pressure, this water freezes binding all ice flakes making the ball more stable.

11.20 Resultant mixture reaches 0°C. 12.5 g of ice and rest is water.

11.21 The first option would have kept water warmer because according to Newton's law of cooling, the rate of loss of heat is directly proportional to the difference of temperature of the body and the surrounding and in the first case the temperature difference is less, so rate of loss of heat will be less.

11.22 $l_{iron} - l_{brass,} = 10\text{cm}$ at all tempertature

$$\therefore l^\circ_{iron}(1 + \alpha_{iron}\Delta t) - l^\circ_{brass}(1 + \alpha_{brass}\Delta t) = 10\text{cm}$$

$$l^\circ_{iron}\,\alpha_{iron} = l^\circ_{brass}\,\alpha_{brass}$$

$$\therefore \frac{l^\circ_{iron}}{l^\circ_{brass}} = \frac{1.8}{1.2} = \frac{3}{2}$$

$$\therefore \frac{1}{2} l^\circ_{brass} = 10\text{cm} \Rightarrow l^\circ_{brass} = 20 \text{ cm}$$

and $l^\circ_{\text{iron}} = 30$ cm

© NCERT not to be republished

11.23

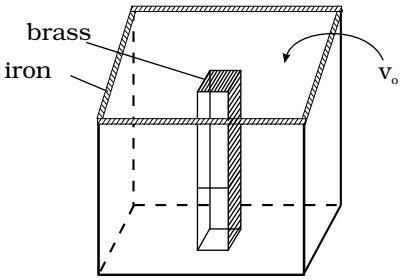

Iron vessel with a brass rod inside

$$\frac{V_{iron}}{V_{brass}} = \frac{6}{3.55}$$

$$V_{iron} - V_{brass} = 100\text{cc} = V_o$$

$$V_{brass}^{rod} = 144.9\text{cc} \quad V_{iron}^{inside} = 244.9\text{cc}$$

11.24 Stress = K × strain

$$= K\frac{\Delta V}{V}$$

$$= K(3\alpha)\Delta t$$

$$= 140 \times 10^9 \times 3 \times 1.7 \times 10^{-5} \times 20$$

$$= 1.428 \times 10^8 \text{ N/m}^2$$

This is about 10^3 times atmospheric pressure.

11.25 $$x = \sqrt{\left(\frac{L}{2} + \frac{\Delta L}{2}\right)^2 - \left(\frac{L}{2}\right)^2}$$

$$\approx \frac{1}{2}\sqrt{2L\ \Delta L}$$

$$\Delta L = \alpha L\ \ \Delta t$$

$$\therefore x \approx \frac{L}{2}\sqrt{2\alpha\ \Delta t}$$

$$\approx 0.11\text{m} \rightarrow 11\text{cm}$$

11.26 **Method I**

Temperature θ at a distance x from one and (that at θ_1) is given by

$\theta = \theta_1 + \frac{x}{L_o}(\theta_2 - \theta_1)$: linear temperature gradient.

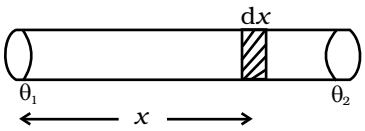

New length of small element of length dx_0

$$dx = dx_o\,(1 + \alpha\theta)$$

$$= dx_o + dx_o\alpha\left[\theta_1 + \frac{x}{L_o}(\theta_2 - \theta_1)\right]$$

Now $\int dx_o = L_o$ and $\int dx = L$: new length

© NCERT not to be republished

Integrating

$$\therefore L = L_o + L_o\alpha\theta_1 + \frac{(\theta_2 - \theta_1)}{L_o}\alpha\int x \;\; dx_o$$

$$= L_o\left(1 + \frac{1}{2}\alpha(\theta_2 + \theta_1)\right) \text{as} \int_0^{L_0} xdx = \frac{1}{2}L_0^2$$

Method II

If temperature of the rod varies linearly, we can assume average temperature to be $\frac{1}{2}(\theta_1 + \theta_2)$ and hence new length

$$L = L_o\left(1 + \frac{1}{2}\alpha(\theta_2 + \theta_1)\right)$$

11.27 (i) 1.8×10^{17} J/S (ii) 7×10^9 kg

(iii) 47.7 N/m^2.

Chapter 12

12.1 (c) adiabatic

A is isobaric process, D is isochoric. Of B and C, B has the smaller slope (magnitude) hence is isothermal. Remaing process is adiabatic.

12.2 (a)

12.3 (c)

12.4 (b)

12.5 (a)

12.6 (b)

12.7 (a), (b) and (d).

12.8 (a), (d)

12.9 (b), (c)

12.10 (a), (c)

12.11 (a), (c)

© NCERT not to be republished

12.12 If the system does work against the surroundings so that it compensates for the heat supplied, the temperature can remain constant.

12.13 $U_p - U_Q$ = W.D. in path 1 on the system + 1000 J

= W.D. in path 2 on the system + Q

$$Q = (-100 + 1000)\text{J} = 900\,\text{J}$$

12.14 Here heat removed is less than the heat supplied and hence the room, including the refrigerator (which is not insulated from the room) becomes hotter.

12.15 Yes. When the gas undergoes adiabatic compression, its temperature increases.

$dQ = dU + dW$

As $dQ = 0$ (adiabatic process)

so $dU = -dW$

In compression, work is done on the system So, dW = -ve

$\Rightarrow dU = +$ ve

So internal energy of the gas increases, i.e. its temperature increases.

12.16 During driving, temperature of the gas increases while its volume remains constant.

So according to Charle's law, at constant V, $P \alpha T$.

Therefore, pressure of gas increases.

12.17 $\dfrac{Q}{Q_1} = \dfrac{T_2}{T_1} = \dfrac{3}{5}$, $Q_1 - Q_2 = 10^3\,\text{J}$

$$Q_1\left(1 - \frac{3}{5}\right) = 10^3\,\text{J} \Rightarrow Q_1 = \frac{5}{2} \times 10^2\,\text{J} = 2500\text{ J},\ Q_2 = 1500\text{J}$$

12.18 $5 \times 7000 \times 10^3 \times 4.2\text{J} = 60 \times 15 \times 10 \times \text{N}$

$$N = \frac{21 \times 7 \times 10^6}{900} = \frac{147}{9} \times 10^3 = 16.3 \times 10^3 \text{ times.}$$

© NCERT not to be republished

12.19 $P(V+\Delta v)^{\gamma} = (P+\Delta p)V^{\gamma}$

$$P\left[1+\gamma\frac{\Delta v}{V}\right] = P\left(1+\frac{\Delta p}{P}\right)$$

$$\gamma\frac{\Delta v}{V} = \frac{\Delta p}{P}; \frac{dv}{dp} = \frac{V}{\gamma p}$$

$$\text{W.D.} = \int_{P_1}^{P_2} p\,dv = \int_{P_1}^{P_2} p\frac{V}{\gamma p}dp = \frac{(P_2-P_1)}{\gamma}V$$

12.20 $\eta = 1-\frac{270}{300} = \frac{1}{10}$

Efficiency of refrigerator $= 0.5\eta = \frac{1}{20}$

If Q is the heat/s transferred at higher temperture then $\frac{W}{Q} = \frac{1}{20}$

or Q = 20W = 20kJ,

and heat removed from lower temperture = 19 kJ.

12.21 $\frac{Q_2}{W} = 5$, $Q_2 = 5\text{W}, Q_1 = 6\text{W}$

$\frac{T_2}{T_1} = \frac{5}{6} = \frac{T}{300}$, $T_2 = 250\text{K} = -23^{\circ}\text{C}$

12.22

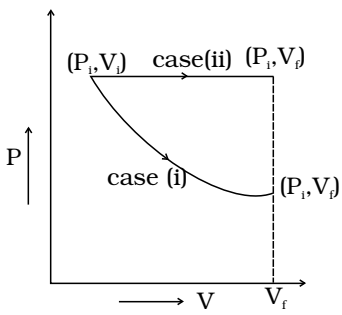

The *P-V* digram for each case is shown in the figure. In case (i) $P_i V_i = P_f V_f$; therfore process is isothermal. Work done = area under the PV curve so work done is more when the gas expands at constant pressure.

12.23 (a) Work done by the gas (Let $PV^{1/2} = A$)

$$\Delta W = \int_{V_1}^{V_2} pdv = A\int_{V_1}^{V_2}\frac{dV}{\sqrt{V}} = A\left[\frac{\sqrt{V}}{1/2}\right]_{V_1}^{V_2} = 2A\left(\sqrt{V_2}-\sqrt{V_1}\right)$$

$$= 2P_1V_1^{1/2}\left[V_2^{1/2}-V_1^{1/2}\right]$$

(b) Since $T = pV/nR = \frac{A}{nR}.\sqrt{V}$

Thus, $\frac{T_2}{T_1} = \sqrt{\frac{V_2}{V_1}} = \sqrt{2}$

(c) Then, the change in internal energy

$$\Delta U = U_2 - W_1 = \frac{3}{2}R(T_2-T_1) = \frac{3}{2}RT_1(\sqrt{2}-1)$$

© NCERT not to be republished

$$\Delta W = 2A\sqrt{V_1}\left(\sqrt{2}-1\right) = 2RT_1\left(\sqrt{2}-1\right)$$

$$\Delta Q = (7/2)RT_1\left(\sqrt{2}-1\right)$$

12.24 (a) A to B

(b) C to D

(c) $W_{AB} = \int_A^B p\,dV = 0; W_{CD} = 0$.

Similarly. $W_{BC} = \left[\int_B^C pdV = k\int_B^C \frac{dV}{V^r} = k\frac{V^{-r+1}}{-R+1}\right]_{V_B}^{V_C}$

$$= \frac{1}{1-\gamma}(P_cV_c - P_BV_B)$$

Similarly, $W_{DA} = \frac{1}{1-\gamma}(P_AV_A - P_DV_D)$

Now $P_C = P_B\left(\frac{V_B}{V_C}\right)^{\gamma} = 2^{-\gamma}P_B$

Similarly, $P_D = P_A\,2^{-\gamma}$

Totat work done = $W_{BC} + W_{DA}$

$$= \frac{1}{1-\gamma}\left[P_BV_B\left(2^{-\gamma+1}-1\right) - P_AV_A\left(2^{-\gamma+1}-1\right)\right]$$

$$= \frac{1}{1-\gamma}(2^{1-\gamma}-1)(P_B-P_A)V_A$$

$$= \frac{3}{2}\left(1-\left(\frac{1}{2}\right)^{2/3}\right)(P_B-P_A)V_A$$

(d) Heat supplied during process A, B

$dQ_{AB} = dU_{AB}$

$$Q_{AB} = \frac{3}{2}nR(T_B-T_A) = \frac{3}{2}(P_B-P_A)V_A$$

Efficiency = $\frac{\text{Net Work done}}{\text{Heat Supplied}} = \left[1-\left(\frac{1}{2}\right)^{2/3}\right]$

12.25 $Q_{AB} = U_{AB} = \frac{3}{2}R(T_B-T_A) = \frac{3}{2}V_A(P_B-P_A)$

$$Q_{Bc} = U_{BC} + W_{BC}$$

© NCERT not to be republished

$$= (3/2)\ P_B(V_C - V_B) + P_B(V_C - V_B)$$

$$= (5/2\ )P_B(V_C - V_A)$$

$Q_{CA} = 0$

$Q_{DA} = (5/2)\ P_A\ (V_A - V_D)$

12.26 Slope of $P = f(V)$, curve at (V_o, P_o)

$$= f'(V_o)$$

Slope of adiabat at (V_o, P_o)

$$= k\ (-\gamma)\ V_o^{-1-\gamma} = -\gamma\ P_o/V_o$$

Now heat absorbed in the process $P = f(V)$

$dQ = dV + dW$

$= nC_v dT + P\,dV$

Since $T = (1/nR)\ PV = (1/nR)\ V f(V)$

$$dT = (1/nR)\ [f(V) + V\ f'(V)]\ dV$$

Thus

$$\left.\frac{dQ}{dV}\right|_{V=V_o} = \frac{CV}{R}[f(V_o) + V_o f'(V_o)] + f(V_o)$$

$$= \left[\frac{1}{\gamma - 1} + 1\right] f(V_o) + \frac{V_o f'(V_o)}{\gamma - 1}$$

$$= \frac{\gamma}{\gamma - 1} P_o + \frac{V_o}{\gamma - 1} f'(V_o)$$

Heat is absorbed when $dQ/dV > 0$ when gas expands, that is when

$\gamma P_o + V_o f'(V_o) > 0$

$f'(V_o) > -\gamma P_o/V_o$

12.27 (a) $P_i = P_a$

(b) $P_f = P_a + \dfrac{k}{A}(V - V_o) = P_a + k(V - V_o)$

(c) All the supplied heat is converted to mechanical energy. No change in internal energy (Perfect gas)

© NCERT not to be republished

$$\Delta Q = P_a(V - V_o) + \frac{1}{2}k(V - V_o)^2 + C_V(T - T_o)$$

where $T_o = P_a V_o/R$,

$T = [P_a + (R/A)\text{-}(V\text{-}V_o)]V/R$

Chapter 13

13.1 (b)

Comment for discussion: This brings in concepts of relative motion and that when collision takes place, it is the relative velocity which changes.

13.2 (d)

Comment for discussion: In the ideal case that we normally consider, each collision transfers twice the magnitude of its normal momentum. On the face EFGH, it transfers only half of that.

13.3 (b)

13.4 (c) This is a constant pressure $(p = Mg/A)$ arrangement.

13.5 (a)

13.6 (d)

Comment for discussion: The usual statement for the perfect gas law somehow emphasizes molecules. If a gas exists in atomic form (perfectly possible) or a combination of atomic and molecular form, the law is not clearly stated.

13.7 (b)

Comment: In a mixture, the average kinetic energy are equating. Hence, distribution in velocity are quite different.

13.8 (d)

Comment for discussion: In this chapter, one has discussed constant pressure and constant volume situations but in real life there are many situations where both change. If the surfaces were rigid, p would rise to 1.1 p. However, as the pressure rises, V also rises such that pv finally is 1.1 RT with $p_{\text{final}} > p$ and $V_{\text{final}} > V$. Hence (d).

13.9 (b),(d)

13.10 (c)

13.11 (a), (d)

© NCERT not to be republished

Comment : The equation <K.E. of translation> = $\left(\frac{3}{2}\right)RT$, <Rotational energy> = RT is taught. The fact that the distribution of the two is independent of each other is not emphasized. They are independently Maxwellian.

13.12 (a), (c)

13.13 (a)

Comment : Conceptually, it is not often clear to the students that elastic collisions with a moving object leads to change in its energy.

13.14 ∴ Molar mass of gold is 197 g mole^{-1}, the number of atoms = 6.0 × 10^{23}

∴ No. of atoms in $39.4\text{g} = \frac{6.0\times10^{23}\times39.4}{197} = 1.2\times10^{23}$

13.15 Keeping P constant, we have

$$V_2 = \frac{V_1T_2}{T_1} = \frac{100\times600}{300} = 200\text{cc}$$

13.16 $\frac{P_1V_1}{T_1} = \frac{P_2V_2}{T_2}$

$$\frac{V_1}{V_2} = \frac{P_2T_1}{P_1T_2} = \frac{2\times300}{400} = \frac{3}{2}$$

$$P_1 = \frac{1}{3}\frac{M}{V_1}c_1^{-2};\quad P_2 = \frac{1}{3}\frac{M}{V_2}c_2^{-2}$$

$$\therefore c_2^{\,2} = c_1^{\,2}\times\frac{V_2}{V_1}\times\frac{P_2}{P_1}$$

$$= (100)^2\times\frac{2}{3}\times2$$

$$c_2 = \frac{200}{\sqrt{3}}\text{m s}^{-1}$$

13.17 $v_{rms} = \sqrt{\frac{v_1^{\,2}+v_2^{\,2}}{2}}$

$$= \sqrt{\frac{(9\times10^6)^2+(1\times10^6)^2}{2}}$$

$$= \sqrt{\frac{(81+1)\times10^{12}}{2}} = \sqrt{41}\times10^6\,\text{m s}^{-1}.$$

13.18 O_2 has 5 degrees of freedom. Therfore, energy per mole $= \frac{5}{2}RT$

∴ For 2 moles of O_2, energy = $5RT$

Neon has 3 degrees of freedom ∴ Energy per mole $= \frac{3}{2}RT$

∴ For 4 mole of neon, energy $= 4\times\frac{3}{2}RT = 6RT$

∴ Total energy = $11RT$.

© NCERT not to be republished

13.19 $l \alpha \frac{1}{d^2}$

$d_1 = 1\,\mathring{A} \qquad \alpha_2 = 2\,\mathring{A}$

$l_1 : l_2 = 4 : 1$

13.20 V_1 = 2.0 litre $\quad V_2$ = 3.0 litre

μ_1 = 4.0 moles $\quad \mu_2$ = 5.0 moles

P_1 = 1.00 atm $\quad P_2$ = 2.00 atm

$P_1V_1 = \mu_1 RT_1 \qquad P_2V_2 = \mu_2 RT_2$

$\mu = \mu_1 + \mu_2 \qquad V = V_1V_2$

For 1 mole $PV = \frac{2}{3}E$

For μ_1 moles $\quad P_1V_1 = \frac{2}{3}\mu_1 E_1$

For μ_2 moles $\quad P_2V_2 = \frac{2}{3}\mu_2 E_2$

Total energy is $(\mu_1 E_1 + \mu_2 E_2) = \frac{3}{2}(P_1V_1 + P_2V_2)$

$$PV = \frac{2}{3}E_{total} = \frac{2}{3}\mu E_{per\,mole}$$

$$P(V_1 + V_2) = \frac{2}{3} \times \frac{3}{2}(P_1V_1 + P_2V_2)$$

$$P = \frac{P_1V_1 + P_2V_2}{V_1 + V_2} \qquad *$$

$$= \left(\frac{1.00 \times 2.0 + 2.00 \times 3.0}{2.0 + 3.0}\right)\text{atm}$$

$$= \frac{8.0}{5.0} = 1.60\,\text{atm.}$$

Comment: This form of ideal gas law represented by Equation marked* becomes very useful for adiabatic changes.

13.21 The average K.E will be the same as conditions of temperature and pressure are the same

$$v_{rms}\ \alpha\ \frac{1}{\sqrt{m}}$$

$$\because m_A > m_B > m_c$$

$$v_C > v_B > v_A$$

© NCERT not to be republished

13.22 We have $0.25 \times 6 \times 10^{23}$ molecules, each of volume $10^{-30}m^3$.

Molecular volume = $2.5 \times 10^{-7}m^3$

Supposing Ideal gas law is valid.

Final volume $= \frac{V_{in}}{100} = \frac{(3)^3 \times 10^{-6}}{100} \approx 2.7 \times 10^{-7}\,m^3$

which is about the molecular volume. Hence, intermolecular forces cannot be neglected. Therfore the ideal gas situation does not hold.

13.23 When air is pumped, more molecules are pumped in. Boyle's law is stated for situation where number of molecules remain constant.

13.24 $\mu = 5.0$

T = 280K

No of atoms $= \mu N_A = 5.0 \times 6.02 \times 10^{23}$

$= 30 \times 10^{23}$

Average kinetic energy per molecule $= \frac{3}{2}kT$

$\therefore$ Total internal energy $= \frac{3}{2}kT \times N$

$= \frac{3}{2} \times 30 \times 10^{23} \times 1.38 \times 10^{-23} \times 280$

$= 1.74 \times 10^4$ J

13.25 Volume occupied by 1gram mole of gas at NTP = 22400cc

$\therefore$ Number of molecules in 1cc of hydrogen

$= \frac{6.023 \times 10^{23}}{22400} = 2.688 \times 10^{19}$

As each diatomic molecule has 5 degrees of freedom, hydrogen being diatomic also has 5 degrees of freedom

$\therefore$ Total no of degrees of freedom = $5 \times 2.688 \times 10^{19}$

$= 1.344 \times 10^{20}$

13.26 Loss in K.E of the gas $= \Delta E = \frac{1}{2}(mn)v_o^{\,2}$

where n = no: of moles.

If its temperature changes by ΔT, then

$n\frac{3}{2}R\Delta T = \frac{1}{2}mn\ v_o^{\,2}$. $\quad \therefore \Delta T = \frac{mv_o^{\,2}}{3R}$

© NCERT not to be republished

13.27 The moon has small gravitational force and hence the escape velocity is small. As the moon is in the proximity of the Earth as seen from the Sun, the moon has the same amount of heat per unit area as that of the Earth. The air molecules have large range of speeds. Even though the rms speed of the air molecules is smaller than the escape velocity on the moon, a significant number of molecules have speed greater than escape velocity and they escape. Now rest of the molecules arrange the speed distribution for the equilibrium temperature. Again a significant number of molecules escape as their speeds exceed escape speed. Hence, over a long time the moon has lost most of its atmosphere.

At 300 K $\quad V_{rms} = \sqrt{\frac{3kT}{m}} = \sqrt{\frac{3\times1.38\times10^{-23}\times300}{7.3\times10^{-26}}} = 1.7\,\text{km/s}$

V_{esc} for moon = 4.6 km/s

(b) As the molecules move higher their potential energy increases and hence kinetic energy decreases and hence temperature reduces.

At greater height more volume is available and gas expands and hence some cooling takes place.

13.28 (This problem is designed to give an idea about cooling by evaporation)

(i)

$$V^2{}_{rms} = \frac{\sum_i n_i v_i^2}{\sum n_i}$$

$$= \frac{10\times(200)^2 + 20\times(400)^2 + 40\times(600)^2 + 20\times(800)^2 + 10\times(1000)^2}{100}$$

$$= \frac{10\times100^2\times(1\times4+2\times16+4\times36+2\times64+1\times100)}{100}$$

$$= 1000\times(4+32+144+128+100) = 408\times1000\,\text{m}^2/\text{s}^2$$

$$\therefore v_{rms} = 639\,\text{m/s}$$

$$\frac{1}{2}mv^2{}_{rms} = \frac{3}{2}kT$$

$$\therefore T = \frac{1}{3}\frac{mv^2{}_{rms}}{k} = \frac{1}{3}\times\frac{3.0\times10^{-26}\times4.08\times10^5}{1.38\times10^{-23}}$$

$$= 2.96\times10^2\,\text{K} = 296\,\text{K}$$

© NCERT not to be republished

(ii) $V^2_{rms} = \dfrac{10\times(200)^2 + 20\times(400)^2 + 40\times(600)^2 + 20\times(800)^2}{90}$

$= \dfrac{10\times100^2\times(1\times4+2\times16+4\times36+2\times64)}{90}$

$= 10000\times\dfrac{308}{9} = 342\times1000\ \text{m}^2/\text{s}^2$

$v_{rms} = 584\text{m/s}$

$T = \dfrac{1}{3}\dfrac{mV^2_{rms}}{k} = 248\text{K}$

13.29 Time $t = \dfrac{\lambda}{v}$

$\lambda = \dfrac{1}{\sqrt{2}\pi d^2 n}$, d = diameter and n = number density

$n = \dfrac{N}{V} = \dfrac{10}{20\times20\times1.5} = 0.0167\,\text{km}^{-3}$

$t = \dfrac{1}{\sqrt{2}\pi d^2 (N/V)\times v}$

$= \dfrac{1}{1.414\times3.14\times(20)^2\times0.0167\times10^{-3}\times150}$

= 225 h

13.30 V_{1x} = speed of molecule inside the box along x direction

n_1 = number of molecules per unit volume

In time Δt, particles moving along the wall will collide if they are within $(V_{1x}\Delta t)$ distance. Let a = area of the wall. No. of particles colliding in time $\Delta t = \dfrac{1}{2}n_i(V_{ix}\Delta t)a$ (factor of 1/2 due to motion towards wall).

In general, gas is in equilibrium as the wall is very large as compared to hole.

$\therefore V_1^2{}_x + V_1^2{}_y + V_1^2{}_z = V^2_{rms}$

$\therefore V_1^2{}_x = \dfrac{V^2_{rms}}{3}$

$\dfrac{1}{2}mV^2_{rms} = \dfrac{3}{2}kT \Rightarrow V^2_{rms} = \dfrac{3kT}{m}$

$\therefore V^2_{1x} = \dfrac{kT}{m}$

$\therefore$ No. of particles colliding in time $\Delta t = \dfrac{1}{2}n_1\sqrt{\dfrac{kT}{m}}\Delta t\, a$. If particles

© NCERT not to be republished

collide along hole, they move out. Similarly outer particles colliding along hole will move in.

$\therefore$ Net particle flow in time $\Delta t = \frac{1}{2}(n_1 - n_2)\sqrt{\frac{kT}{m}}\Delta t\, a$ as temperature is same in and out.

$pV = \mu RT \Rightarrow \mu = \frac{PV}{RT}$

$n = \frac{\mu N_A}{V} = \frac{PN_A}{RT}$

After some time τ pressure changes to p_1' inside

$\therefore n_1' = \frac{P_1' N_A}{RT}$

$n_1 V - n_1' V$ = no. of particle gone out $= \frac{1}{2}(n_1 - n_2)\sqrt{\frac{kT}{m}}\tau a$

$\therefore \frac{P_1 N_A}{RT}V - \frac{P_1' N_A}{RT}V = \frac{1}{2}(P_1 - P_2)\frac{N_A}{RT}\sqrt{\frac{kT}{m}}\tau a$

$\therefore \tau = 2\left(\frac{P_1 - P_1'}{P_1 - P_2}\right)\frac{V}{a}\sqrt{\frac{m}{kT}}$

$= 2\left(\frac{1.5 - 1.4}{1.5 - 1.0}\right)\frac{5 \times 1.00}{0.01 \times 10^{-6}}\sqrt{\frac{46.7 \times 10^{-27}}{1.38 \times 10^{-23} \times 300}}$

$= 1.38 \times 10^5$ s

13.31 n = no. of molecules per unit volume

v_{rms} = rms speed of gas molecules

When block is moving with speed v_o, relative speed of molecules w.r.t. front face = $v + v_o$

Coming head on, momentum transferred to block per collission $= 2m\,(v+v_o)$, where m = mass of molecule.

No. of collission in time $\Delta t = \frac{1}{2}(v + v_o)n\Delta t A$, where A = area of cross section of block and factor of 1/2 appears due to particles moving towards block.

$\therefore$ Momentum transferred in time $\Delta t = m(v + v_o)^2 nA\Delta t$ from front surface

Similarly momentum transferred in time $\Delta t = m(v - v_o)^2 nA\Delta t$ from back surface

$\therefore$ Net force (drag force) $= mnA\left[(v + v_o) - (v - v_o)^2\right]$ from front

$= mnA\,(4vv_o) = (4mnAv)v_o$

$= (4\rho Av)v_o$

© NCERT not to be republished

We also have $\frac{1}{2}mv^2 = \frac{1}{2}kT$ (v - is the velocity along x-axis)

Therefore, $v = \sqrt{\frac{kT}{m}}$.

Thus drag $= 4\rho A\sqrt{\frac{kT}{m}}v_0$.

Chapter 14

14.1 (b)

14.2 (b)

14.3 (d)

14.4 (c)

14.5 (c)

14.6 (d)

14.7 (b)

14.8 (a)

14.9 (c)

14.10 (a)

14.11 (b)

14.12 (a), (c)

14.13 (a), (c)

14.14 (d), (b)

14.15 (a), (b), (d)

14.16 (a), (b), (c)

14.17 (a), (b) (d)

14.18 (a), (c), (d)

14.19 (i) (A),(C),(E),(G) (ii) (B), (D), (F), (H)

14.20 $2kx$ towards left.

14.21 (a) Acceleration is directly proportional to displacement.

(b) Acceleration is directed opposite to displacement.

14.22 When the bob of the pendulum is displaced from the mean position so that $\sin\theta \cong \theta$

© NCERT not to be republished

14.23 $+\omega$

14.24 Four

14.25 -ve

14.27

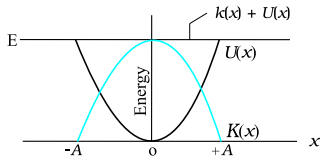

(b)

14.28 $l_m = \frac{1}{6} l_E = \frac{1}{6}$ m

14.29 If mass m moves down by h, then the spring extends by $2h$ (because each side expands by h). The tension along the string and spring is the same.

In equilibrium

$$mg = 2\,(k.\ 2h)$$

where k is the spring constant.

On pulling the mass down by x,

$$F = \cancel{mg} - 2k\,(\cancel{2h} + 2x)$$

$$= -\,4kx$$

So. $T = 2\pi\sqrt{\frac{m}{4k}}$

14.30 $y = \sqrt{2}\sin(\omega t - \pi/4);\ T = 2\pi/\omega$

14.31 $\frac{A}{\sqrt{2}}$

14.32 $U = U_o(1 - \cos\alpha x)$

$$F = \frac{-dU}{dx} = \frac{-d}{dx}(U_o - U_o\cos\alpha x)$$

$$= -U_o\alpha\sin\alpha x$$

$$\simeq -U_o\alpha\alpha x \quad (\text{for small } \alpha x, \sin\alpha x \sim \alpha x)$$

$$= -U_o\alpha^2 x$$

We know that $F = -kx$

So, $k = U_o\alpha^2$

$$T = 2\pi\sqrt{\frac{m}{U_o\alpha^2}}$$

© NCERT not to be republished

14.33 $x = 5 \sin 5t$.

14.34 $\theta_1 = \theta_o \sin(\omega t + \delta_1)$

$\theta_2 = \theta_o \sin(\omega t + \delta_2)$

For the first, $\theta = 2°, \therefore \sin(\omega t + \delta_1) = 1$

For the 2nd, $\theta = -1°, \therefore \sin(\omega t + \delta_2) = -1/2$

$\therefore \omega t + \delta_1 = 90°, \omega t + \delta_2 = -30°$

$\therefore \delta_1 - \delta_2 = 120°$

14.35 (a) Yes.

(b) Maximum weight = $Mg + MA\omega^2$

$$= 50 \times 9.8 + 50 \times \frac{5}{100} \times (2\pi \times 2)^2$$

= 490 + 400 = 890N.

Minimum weight = $Mg - MA\omega^2$

$$= 50 \times 9.8 - 50 \times \frac{5}{100} \times (2\pi \times 2)^2$$

= 490–400

= 90 N.

Maximum weight is at the topmost position,

Minimum weight is at the lowermost position.

14.36 (a) 2cm (b) 2.8 s^{-1}

14.37 Let the log be pressed and let the vertical displacement at the equilibrium position be x_o.

At equilibrium

mg = Buoyant force

$= Ax_o\rho g$

When it is displaced by a further displacement x, the buoyant force is $A(x_o + x)\rho g$.

Net restoning force

= Buoyant force – weight

$= A(x_o + x)\rho g - mg$

$= (A\rho g)x$. i.e. proportional to x.

$$\therefore T = 2\pi\sqrt{\frac{m}{A\rho g}}$$

© NCERT not to be republished

14.38

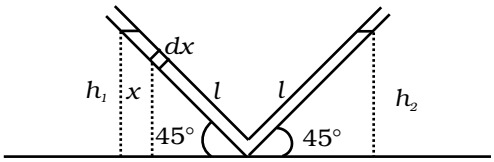

Consider the liquid in the length dx. It's mass is $A\rho dx$ at a height x.

PE = $A\rho dx\, gx$

The PE of the left column

$$= \int_o^{h_1} A\rho gx dx$$

$$= A\rho g \frac{x^2}{2}\Big|_o^{h_1} = A\rho g \frac{h_1^{\,2}}{2} = \frac{A\rho g l^2 \sin^2 45°}{2}$$

Similarly, P.E. of the right column $= A\rho g \dfrac{h_2^{\,2}}{2} = \dfrac{A\rho g l^2 \sin^2 45°}{2}$

$h_1 = h_2 = l \sin 45°$ where l is the length of the liquid in one arm of the tube.

Total P.E. $= A\rho g h^2 = A\rho g l^2 \sin^2 45° = \dfrac{A\rho g l^2}{2}$

If the change in liquid level along the tube in left side in y, then length of the liquid in left side is l–y and in the right side is $l + y$.

Total P.E. $= A\rho g(l-y)^2 \sin^2 45° + A\rho g(l+y)^2 \sin^2 45°$

Change in PE = $(PE)_f - (PE)_i$

$$= \frac{A\rho g}{2}\left[(l-y)^2 + (l+y)^2 - l^2\right]$$

$$= \frac{A\rho g}{2}\left[\cancel{l^2} + y^2 - \cancel{2ly} + l^2 + y^2 + \cancel{2ly} - \cancel{l^2}\right]$$

$$= A\rho g\left[y^2 + l^2\right]$$

Change in K.E. $= \dfrac{1}{2} A\rho 2l\dot{y}^2$

Change in total energy = 0

$$\Delta(P.E) + \Delta(K.E) = 0$$

$$A\rho g\left[l^2 + y^2\right] + A\rho l\dot{y}^2 = 0$$

Differentiating both sides w.r.t. time,

© NCERT not to be republished

$$A\rho g\left[0+2y\frac{dy}{dt}\right]+2A\rho l\dot{y}\ddot{y}=0$$

$$2A\rho gy+2A\rho l\ddot{y}=0$$

$$l\ddot{y}+gy=0$$

$$\ddot{y}+\frac{g}{l}y=0$$

$$\omega^2=\frac{g}{l}$$

$$\omega=\sqrt{\frac{g}{l}}$$

$$T=2\pi\sqrt{\frac{l}{g}}$$

14.39 Accelertation due to gravity at $P=\frac{g.x}{R}$, where g is the acceleration at the surface.

Force $=\frac{mgx}{R}=-k.x,\quad k=\frac{mg}{R}$

Motion will be SHM with time period $T=\sqrt{\frac{m}{K}}=2\pi\sqrt{\frac{R}{g}}$

14.40 Assume that t = 0 when $\theta = \theta_0$. Then,

$\theta = \theta_0 \cos \omega t$

Given a seconds pendulum $\omega = 2\pi$

At time t_1, let $\theta = \theta_0/2$

$\therefore \quad \cos 2\pi t_1 = 1/2 \quad \Rightarrow t_1=\frac{1}{6}$

$\dot{\theta}=-\theta_0 2\pi \sin\ 2\pi t \quad \left[\dot{\theta}=\frac{d\theta}{dt}\right]$

At t_1 = 1/6

$\dot{\theta}=-\theta_0 2\pi \sin\frac{2\pi}{6}=-\sqrt{3}\pi\theta_0$

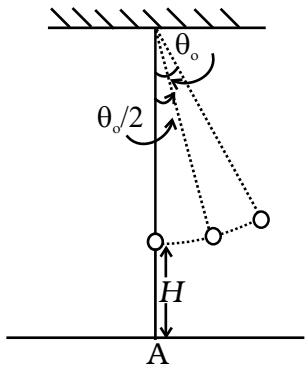

Thus the linear velocity is

$u=-\sqrt{3}\pi\theta_0 l$ perpendicular to the string.

The vertical component is

$u_y=-\sqrt{3}\pi\theta_0 l\sin\theta_0$

© NCERT not to be republished

and the horizontal component is

$$u_x = -\sqrt{3}\pi\theta_0 l\cos\theta_0$$

At the time it snaps, the vertical height is

$$H' = H + l\left(1 - \cos\left(\theta_0/2\right)\right)$$

Let the time required for fall be t, then

$H' = u_y t + (1/2)gt^2$ (notice g is also in the negative direction)

Or, $\frac{1}{2}gt^2 + \sqrt{3}\pi\theta_0 l\sin\theta_0 t - H' = 0$

$$\therefore t = \frac{-\sqrt{3}\pi\theta_0 l\sin\theta_0 \pm \sqrt{3\pi^2\theta_0^2 e^2\sin^2\theta_0 + 2gH'}}{g}$$

$$\simeq \frac{-\sqrt{3}\pi l\theta_0^2 \pm \sqrt{3\pi^2\theta_0^4 l^2 + 2gH'}}{g}$$

Neglecting terms of order θ_0^2 and heigher,

$$t \simeq \sqrt{\frac{2H'}{g}}.$$

Now $H' \simeq H + l(1-1) = H \therefore t \simeq \sqrt{\frac{2H}{g}}$

The distance travelled in the x direction is $u_x t$ to the left of where it snapped.

$$X = \sqrt{3}\pi\theta_0 l\cos\theta_0\sqrt{\frac{2H}{g}}$$

To order of θ_0,

$$X = \sqrt{3}\pi\theta_0 l\sqrt{\frac{2H}{g}} = \sqrt{\frac{6H}{g}}\theta_0 l.$$

At the time of snapping, the bob was

$l\sin\theta_0 \simeq l\theta_0$ distance from A.

Thus, the distance from A is

$$l\theta_0 - \sqrt{\frac{6H}{g}}l\theta_0 = l\theta_0\left(1 - \sqrt{6H/g}\right).$$

© NCERT not to be republished

Chapter 15

15.1 (b)

15.2 (c)

15.3 (c)

15.4 (c)

15.5 (b)

15.6 (c)

15.7 (d)

15.8 (b)

15.9 (b)

15.10 (c)

15.11 (a), (b), (c)

15.12 (b), (c)

15.13 (c), (d)

15.14 (b), (c), (d)

15.15 (a), (b), (d)

15.16 (a), (b)

15.17 (a), (b), (d), (e)

15.18 Wire of twice the length vibrates in its second harmonic. Thus if the tuning fork resonaters at *L*, it will resonate at 2*L*.

15.19 L/2 as λ is constant.

15.20 517 Hz.

15.21 5cm

15.22 1/3. Since frequency $\alpha\sqrt{\frac{1}{m}}$ $m = \pi r^2 \rho$

15.23 2184°C, since $C\alpha\sqrt{T}$

15.24 $\frac{1}{n_1 - n_2}$

15.25 343 m s^{-1}. $\left[n = \frac{1}{2l}\sqrt{\frac{T}{m}}\right]$

15.26 3nd harmonic $\left[\text{since } n_o = \frac{v}{4l} = 412.5 \text{ with } v = 330\,\text{m/s}\right]$

15.27 412.5Hz $\left[n' = n\left(\frac{c}{c-v}\right)\right]$

© NCERT not to be republished

15.28 Stationary waves; 20cm

15.29 (a) 9.8×10^{-4}s. (b) Nodes-A, B, C, D, E. Antinodes-A^1, C^1. (c) 1.41m.

15.30 (a) 348.16 ms^{-1}

(b) 336 m/s

(c) Resonance will be observed at 17cm length of air column, only intensity of sound heard may be greater due to more complete reflection of the sound waves at the mercury surface.

15.31 From the relation, $\nu = \frac{nv}{2L}$, the result follows.

15.32 $t = \left[\frac{6400-3500}{8} + \frac{2500}{5} + \frac{1000}{8}\right] \times 2$

= 1975 s.

= 32 minute 55 second.

15.33 $c = \sqrt{\frac{3P}{\rho}} = \sqrt{\frac{3RT}{M}}, v = \sqrt{\frac{\gamma P}{\rho}} = \sqrt{\frac{\gamma RT}{M}}$

$\frac{c}{v} = \sqrt{\frac{3}{\gamma}}$ *and* $\gamma = \frac{7}{5}$ for diatomic gases.

15.34 (a) (ii), (b) (iv), (c) (iii), (d) (i).

15.35 (a) 5m, (b) 5m, (c) 50Hz, (d) 250ms^{-1}, (e) 500π ms^{-1}.

15.36 (a) 6.4π radian, (b) 0.8π radian, (c) π radian, (d) 3π /2 radian, (e) 80π radian.

© NCERT not to be republished