Page No 271:

Question 1:

A point is on the x-axis. What are its y-coordinates and z-coordinates?

Answer:

If a point is on the x-axis, then its y-coordinates and z-coordinates are zero.

Question 2:

A point is in the XZ-plane. What can you say about its y-coordinate?

Answer:

If a point is in the XZ plane, then its y-coordinate is zero.

Question 3:

Name the octants in which the following points lie:

(1, 2, 3), (4, –2, 3), (4, –2, –5), (4, 2, –5), (–4, 2, –5), (–4, 2, 5),

(–3, –1, 6), (2, –4, –7)

Answer:

The x-coordinate, y-coordinate, and z-coordinate of point (1, 2, 3) are all positive. Therefore, this point lies in octant I.

The x-coordinate, y-coordinate, and z-coordinate of point (4, –2, 3) are positive, negative, and positive respectively. Therefore, this point lies in octant IV.

The x-coordinate, y-coordinate, and z-coordinate of point (4, –2, –5) are positive, negative, and negative respectively. Therefore, this point lies in octant VIII.

The x-coordinate, y-coordinate, and z-coordinate of point (4, 2, –5) are positive, positive, and negative respectively. Therefore, this point lies in octant V.

The x-coordinate, y-coordinate, and z-coordinate of point (–4, 2, –5) are negative, positive, and negative respectively. Therefore, this point lies in octant VI.

The x-coordinate, y-coordinate, and z-coordinate of point (–4, 2, 5) are negative, positive, and positive respectively. Therefore, this point lies in octant II.

The x-coordinate, y-coordinate, and z-coordinate of point (–3, –1, 6) are negative, negative, and positive respectively. Therefore, this point lies in octant III.

The x-coordinate, y-coordinate, and z-coordinate of point (2, –4, –7) are positive, negative, and negative respectively. Therefore, this point lies in octant VIII.

Question 4:

Fill in the blanks:

Answer:

(i) The x-axis and y-axis taken together determine a plane known as $\underline{\text{XY} - \text{plane}}$.

(ii) The coordinates of points in the XY-plane are of the form $\underline{(x, y, 0)}$.

(iii) Coordinate planes divide the space into $\underline{\text{eight}}$ octants.

Page No 273:

Question 1:

Find the distance between the following pairs of points:

(i) (2, 3, 5) and (4, 3, 1) (ii) (–3, 7, 2) and (2, 4, –1)

(iii) (–1, 3, –4) and (1, –3, 4) (iv) (2, –1, 3) and (–2, 1, 3)

Answer:

The distance between points $P(x_1, y_1, z_1)$ and $P(x_2, y_2, z_2)$ is given by

$$PQ = \sqrt{(x_2 - x_1)^2 + (y_2 - y_1)^2 + (z_2 - z_1)^2}$$

(i) Distance between points (2, 3, 5) and (4, 3, 1)

$$= \sqrt{(4-2)^2 + (3-3)^2 + (1-5)^2}$$
$$= \sqrt{(2)^2 + (0)^2 + (-4)^2}$$
$$= \sqrt{4+16}$$
$$= \sqrt{20}$$
$$= 2\sqrt{5}$$

(ii) Distance between points (–3, 7, 2) and (2, 4, –1)

$$= \sqrt{(2+3)^2 + (4-7)^2 + (-1-2)^2}$$
$$= \sqrt{(5)^2 + (-3)^2 + (-3)^2}$$
$$= \sqrt{25+9+9}$$
$$= \sqrt{43}$$

(iii) Distance between points (–1, 3, –4) and (1, –3, 4)

$$= \sqrt{(1+1)^2 + (-3-3)^2 + (4+4)^2}$$
$$= \sqrt{(2)^2 + (-6)^3 + (8)^2}$$
$$= \sqrt{4+36+64} = \sqrt{104} = 2\sqrt{26}$$

(iv) Distance between points (2, –1, 3) and (–2, 1, 3)

$$= \sqrt{(-2-2)^2 + (1+1)^2 + (3-3)^2}$$
$$= \sqrt{(-4)^2 + (2)^2 + (0)^2}$$
$$= \sqrt{16+4}$$
$$= \sqrt{20}$$
$$= 2\sqrt{5}$$

Question 2:

Show that the points (–2, 3, 5), (1, 2, 3) and (7, 0, –1) are collinear.

Answer:

Let points (–2, 3, 5), (1, 2, 3), and (7, 0, –1) be denoted by P, Q, and R respectively.

Points P, Q, and R are collinear if they lie on a line.

$$PQ = \sqrt{(1+2)^2 + (2-3)^2 + (3-5)^2}$$
$$= \sqrt{(3)^2 + (-1)^2 + (-2)^2}$$
$$= \sqrt{9+1+4}$$
$$= \sqrt{14}$$

$$QR = \sqrt{(7-1)^2 + (0-2)^2 + (-1-3)^2}$$
$$= \sqrt{(6)^2 + (-2)^2 + (-4)^2}$$
$$= \sqrt{36+4+16}$$
$$= \sqrt{56}$$
$$= 2\sqrt{14}$$

$$PR = \sqrt{(7+2)^2 + (0-3)^2 + (-1-5)^2}$$
$$= \sqrt{(9)^2 + (-3)^2 + (-6)^2}$$
$$= \sqrt{81+9+36}$$
$$= \sqrt{126}$$
$$= 3\sqrt{14}$$

Here, PQ + QR $= \sqrt{14} + 2\sqrt{14} = 3\sqrt{14}$ = PR

Hence, points P(–2, 3, 5), Q(1, 2, 3), and R(7, 0, –1) are collinear.

Question 3:

Verify the following:

(i) (0, 7, –10), (1, 6, –6) and (4, 9, –6) are the vertices of an isosceles triangle.

(ii) (0, 7, 10), (–1, 6, 6) and (–4, 9, 6) are the vertices of a right angled triangle.

(iii) (–1, 2, 1), (1, –2, 5), (4, –7, 8) and (2, –3, 4) are the vertices of a parallelogram.

Answer:

(i) Let points (0, 7, –10), (1, 6, –6), and (4, 9, –6) be denoted by A, B, and C respectively.

$$\begin{aligned}AB &= \sqrt{(1-0)^2+(6-7)^2+(-6+10)^2}\\ &= \sqrt{(1)^2+(-1)^2+(4)^2}\\ &= \sqrt{1+1+16}\\ &= \sqrt{18}\\ &= 3\sqrt{2}\end{aligned}$$

$$\begin{aligned}BC &= \sqrt{(4-1)^2+(9-6)^2+(-6+6)^2}\\ &= \sqrt{(3)^2+(3)^2}\\ &= \sqrt{9+9} = \sqrt{18} = 3\sqrt{2}\end{aligned}$$

$$\begin{aligned}CA &= \sqrt{(0-4)^2+(7-9)^2+(-10+6)^2}\\ &= \sqrt{(-4)^2+(-2)^2+(-4)^2}\\ &= \sqrt{16+4+16} = \sqrt{36} = 6\end{aligned}$$

Here, AB = BC ≠ CA

Thus, the given points are the vertices of an isosceles triangle.

(ii) Let (0, 7, 10), (–1, 6, 6), and (–4, 9, 6) be denoted by A, B, and C respectively.

$$\begin{aligned}AB &= \sqrt{(-1-0)^2+(6-7)^2+(6-10)^2}\\ &= \sqrt{(-1)^2+(-1)^2+(-4)^2}\\ &= \sqrt{1+1+16} = \sqrt{18}\\ &= 3\sqrt{2}\end{aligned}$$

$$\begin{aligned}BC &= \sqrt{(-4+1)^2+(9-6)^2+(6-6)^2}\\ &= \sqrt{(-3)^2+(3)^2+(0)^2}\\ &= \sqrt{9+9} = \sqrt{18}\\ &= 3\sqrt{2}\end{aligned}$$

$$\begin{aligned}CA &= \sqrt{(0+4)^2+(7-9)^2+(10-6)^2}\\ &= \sqrt{(4)^2+(-2)^2+(4)^2}\\ &= \sqrt{16+4+16}\\ &= \sqrt{36}\\ &= 6\end{aligned}$$

Now, $AB^2 + BC^2 = \left(3\sqrt{2}\right)^2 + \left(3\sqrt{2}\right)^2 = 18 + 18 = 36 = AC^2$

Therefore, by Pythagoras theorem, ABC is a right triangle.

Hence, the given points are the vertices of a right-angled triangle.

(iii) Let (–1, 2, 1), (1, –2, 5), (4, –7, 8), and (2, –3, 4) be denoted by A, B, C, and D respectively.

$$\begin{aligned} AB &= \sqrt{(1+1)^2+(-2-2)^2+(5-1)^2} \\ &= \sqrt{4+16+16} \\ &= \sqrt{36} \\ &= 6 \end{aligned}$$

$$\begin{aligned} BC &= \sqrt{(4-1)^2+(-7+2)^2+(8-5)^2} \\ &= \sqrt{9+25+9} = \sqrt{43} \end{aligned}$$

$$\begin{aligned} CD &= \sqrt{(2-4)^2+(-3+7)^2+(4-8)^2} \\ &= \sqrt{4+16+16} \\ &= \sqrt{36} \\ &= 6 \end{aligned}$$

$$\begin{aligned} DA &= \sqrt{(-1-2)^2+(2+3)^2+(1-4)^2} \\ &= \sqrt{9+25+9} = \sqrt{43} \end{aligned}$$

Here, AB = CD = 6, BC = AD = $\sqrt{43}$

Hence, the opposite sides of quadrilateral ABCD, whose vertices are taken in order, are equal.

Therefore, ABCD is a parallelogram.

Hence, the given points are the vertices of a parallelogram.

Question 4:

Find the equation of the set of points which are equidistant from the points (1, 2, 3) and (3, 2, –1).

Answer:

Let P (x, y, z) be the point that is equidistant from points A(1, 2, 3) and B(3, 2, –1).

Accordingly, PA = PB

$$\Rightarrow PA^2 = PB^2$$

$$\Rightarrow (x-1)^2+(y-2)^2+(z-3)^2 = (x-3)^2+(y-2)^2+(z+1)^2$$

$\Rightarrow x^2 - 2x + 1 + y^2 - 4y + 4 + z^2 - 6z + 9 = x^2 - 6x + 9 + y^2 - 4y + 4 + z^2 + 2z + 1$

$\Rightarrow -2x - 4y - 6z + 14 = -6x - 4y + 2z + 14$

$\Rightarrow -2x - 6z + 6x - 2z = 0$

$\Rightarrow 4x - 8z = 0$

$\Rightarrow x - 2z = 0$

Thus, the required equation is $x - 2z = 0$.

Question 5:

Find the equation of the set of points P, the sum of whose distances from A (4, 0, 0) and B (–4, 0, 0) is equal to 10.

Answer:

Let the coordinates of P be (x, y, z).

The coordinates of points A and B are (4, 0, 0) and (–4, 0, 0) respectively.

It is given that PA + PB = 10.

$$\Rightarrow \sqrt{(x-4)^2 + y^2 + z^2} + \sqrt{(x+4)^2 + y^2 + z^2} = 10$$
$$\Rightarrow \sqrt{(x-4)^2 + y^2 + z^2} = 10 - \sqrt{(x+4)^2 + y^2 + z^2}$$

On squaring both sides, we obtain

$$\Rightarrow (x-4)^2 + y^2 + z^2 = 100 - 20\sqrt{(x+4)^2 + y^2 + z^2} + (x+4)^2 + y^2 + z^2$$
$$\Rightarrow x^2 - 8x + 16 + y^2 + z^2 = 100 - 20\sqrt{x^2 + 8x + 16 + y^2 + z^2} + x^2 + 8x + 16 + y^2 + z^2$$
$$\Rightarrow 20\sqrt{x^2 + 8x + 16 + y^2 + z^2} = 100 + 16x$$
$$\Rightarrow 5\sqrt{x^2 + 8x + 16 + y^2 + z^2} = (25 + 4x)$$

On squaring both sides again, we obtain

$25 (x^2 + 8x + 16 + y^2 + z^2) = 625 + 16x^2 + 200x$

$\Rightarrow 25x^2 + 200x + 400 + 25y^2 + 25z^2 = 625 + 16x^2 + 200x$

$\Rightarrow 9x^2 + 25y^2 + 25z^2 - 225 = 0$

Thus, the required equation is $9x^2 + 25y^2 + 25z^2 - 225 = 0$.

Page No 277:

Question 1:

Find the coordinates of the point which divides the line segment joining the points (–2, 3, 5) and (1, –4, 6) in the ratio (i) 2:3 internally, (ii) 2:3 externally.

Answer:

(i) The coordinates of point R that divides the line segment joining points P (x_1, y_1, z_1) and Q (x_2, y_2, z_2) internally in the ratio m: n are

$$\left(\frac{mx_2+nx_1}{m+n}, \frac{my_2+ny_1}{m+n}, \frac{mz_2+nz_1}{m+n}\right).$$

Let R (x, y, z) be the point that divides the line segment joining points(–2, 3, 5) and (1, –4, 6) internally in the ratio 2:3

$$x=\frac{2(1)+3(-2)}{2+3}, y=\frac{2(-4)+3(3)}{2+3}, \text{ and } z=\frac{2(6)+3(5)}{2+3}$$
$$\text{i.e., } x=\frac{-4}{5}, y=\frac{1}{5}, \text{ and } z=\frac{27}{5}$$

Thus, the coordinates of the required point are $\left(-\frac{4}{5}, \frac{1}{5}, \frac{27}{5}\right)$.

(ii) The coordinates of point R that divides the line segment joining points P (x_1, y_1, z_1) and Q (x_2, y_2, z_2) externally in the ratio m: n are

$$\left(\frac{mx_2-nx_1}{m-n}, \frac{my_2-ny_1}{m-n}, \frac{mz_2-nz_1}{m-n}\right).$$

Let R (x, y, z) be the point that divides the line segment joining points(–2, 3, 5) and (1, –4, 6) externally in the ratio 2:3

$$x=\frac{2(1)-3(-2)}{2-3}, y=\frac{2(-4)-3(3)}{2-3}, \text{ and } z=\frac{2(6)-3(5)}{2-3}$$
$$\text{i.e., } x=-8, y=17, \text{ and } z=3$$

Thus, the coordinates of the required point are (–8, 17, 3).

Question 2:

Given that P (3, 2, –4), Q (5, 4, –6) and R (9, 8, –10) are collinear. Find the ratio in which Q divides PR.

Answer:

Let point Q (5, 4, –6) divide the line segment joining points P (3, 2, –4) and R (9, 8, –10) in the ratio k:1.

Therefore, by section formula,

$$(5,4,-6)=\left(\frac{k(9)+3}{k+1},\frac{k(8)+2}{k+1},\frac{k(-10)-4}{k+1}\right)$$

$$\Rightarrow \frac{9k+3}{k+1}=5$$
$$\Rightarrow 9k+3=5k+5$$
$$\Rightarrow 4k=2$$
$$\Rightarrow k=\frac{2}{4}=\frac{1}{2}$$

Thus, point Q divides PR in the ratio 1:2.

Question 3:

Find the ratio in which the YZ-plane divides the line segment formed by joining the points (–2, 4, 7) and (3, –5, 8).

Answer:

Let the YZ planedivide the line segment joining points (–2, 4, 7) and (3, –5, 8) in the ratio k:1.

Hence, by section formula, the coordinates of point of intersection are given by

$$\left(\frac{k(3)-2}{k+1},\frac{k(-5)+4}{k+1},\frac{k(8)+7}{k+1}\right)$$

On the YZ plane, the x-coordinate of any point is zero.

$$\frac{3k-2}{k+1}=0$$
$$\Rightarrow 3k-2=0$$
$$\Rightarrow k=\frac{2}{3}$$

Thus, the YZ plane divides the line segment formed by joining the given points in the ratio 2:3.

Question 4:

Using section formula, show that the points A (2, –3, 4), B (–1, 2, 1) and $C\left(0,\frac{1}{3},2\right)$ are collinear.

Answer:

The given points are A (2, –3, 4), B (–1, 2, 1), and $C\left(0,\frac{1}{3},2\right)$.

Let P be a point that divides AB in the ratio k:1.

Hence, by section formula, the coordinates of P are given by

$$\left(\frac{k(-1)+2}{k+1}, \frac{k(2)-3}{k+1}, \frac{k(1)+4}{k+1}\right)$$

Now, we find the value of k at which point P coincides with point C.

By taking $\frac{-k+2}{k+1}=0$, we obtain k = 2.

For k = 2, the coordinates of point P are $\left(0, \frac{1}{3}, 2\right)$.

i.e., $C\left(0, \frac{1}{3}, 2\right)$ is a point that divides AB externally in the ratio 2:1 and is the same as point P.

Hence, points A, B, and C are collinear.

Question 5:

Find the coordinates of the points which trisect the line segment joining the points P (4, 2, –6) and Q (10, –16, 6).

Answer:

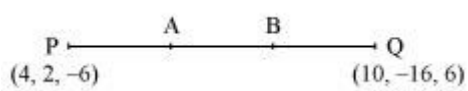

Let A and B be the points that trisect the line segment joining points P (4, 2, –6) and Q (10, –16, 6)

Point A divides PQ in the ratio 1:2. Therefore, by section formula, the coordinates of point A are given by

$$\left(\frac{1(10)+2(4)}{1+2}, \frac{1(-16)+2(2)}{1+2}, \frac{1(6)+2(-6)}{1+2}\right)=(6,-4,-2)$$

Point B divides PQ in the ratio 2:1. Therefore, by section formula, the coordinates of point B are given by

$$\left(\frac{2(10)+1(4)}{2+1}, \frac{2(-16)+1(2)}{2+1}, \frac{2(6)-1(6)}{2+1}\right)=(8,-10,2)$$

Thus, (6, –4, –2) and (8, –10, 2) are the points that trisect the line segment joining points P (4, 2, –6) and Q (10, –16, 6).

Page No 278:

Question 1:

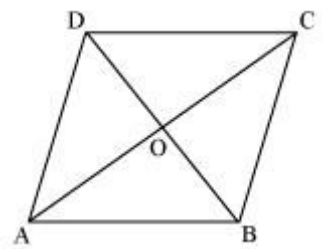

Three vertices of a parallelogram ABCD are A (3, –1, 2), B (1, 2, –4) andC (–1, 1, 2). Find the coordinates of the fourth vertex.

Answer:

The three vertices of a parallelogram ABCD are given as A (3, –1, 2), B (1, 2, –4), and C (–1, 1, 2). Let the coordinates of the fourth vertex be D (x, y, z).

We know that the diagonals of a parallelogram bisect each other.

Therefore, in parallelogram ABCD, AC and BD bisect each other.

∴Mid-point of AC = Mid-point of BD

$$\Rightarrow \left(\frac{3-1}{2}, \frac{-1+1}{2}, \frac{2+2}{2}\right) = \left(\frac{x+1}{2}, \frac{y+2}{2}, \frac{z-4}{2}\right)$$

$$\Rightarrow (1, 0, 2) = \left(\frac{x+1}{2}, \frac{y+2}{2}, \frac{z-4}{2}\right)$$

$$\Rightarrow \frac{x+1}{2} = 1, \frac{y+2}{2} = 0, \text{ and } \frac{z-4}{2} = 2$$

⇒ x = 1, y = –2, and z = 8

Thus, the coordinates of the fourth vertex are (1, –2, 8).

Question 2:

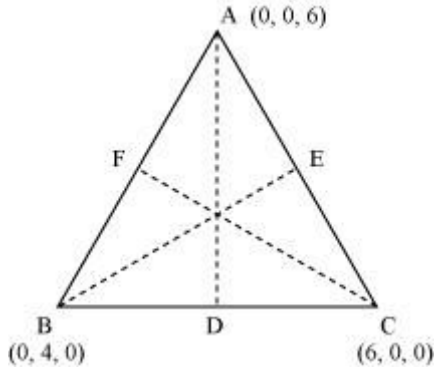

Find the lengths of the medians of the triangle with vertices A (0, 0, 6), B (0, 4, 0) and (6, 0, 0).

Answer:

Let AD, BE, and CF be the medians of the given triangle ABC.

Since AD is the median, D is the mid-point of BC.

∴Coordinates of point D = $\left(\frac{0+6}{2}, \frac{4+0}{2}, \frac{0+0}{2}\right)$ = (3, 2, 0)

$AD = \sqrt{(0-3)^2 + (0-2)^2 + (6-0)^2} = \sqrt{9+4+36} = \sqrt{49} = 7$

Since BE is the median, E is the mid-point of AC.

$\therefore$ Coordinates of point E $= \left(\frac{0+6}{2}, \frac{0+0}{2}, \frac{6+0}{2}\right) = (3, 0, 3)$

$BE = \sqrt{(3-0)^2 + (0-4)^2 + (3-0)^2} = \sqrt{9+16+9} = \sqrt{34}$

Since CF is the median, F is the mid-point of AB.

$\therefore$ Coordinates of point F $= \left(\frac{0+0}{2}, \frac{0+4}{2}, \frac{6+0}{2}\right) = (0, 2, 3)$

Length of CF $= \sqrt{(6-0)^2 + (0-2)^2 + (0-3)^2} = \sqrt{36+4+9} = \sqrt{49} = 7$

Thus, the lengths of the medians of ΔABC are $7, \sqrt{34}$, and 7.

Question 3:

If the origin is the centroid of the triangle PQR with vertices P (2a, 2, 6), Q (–4, 3b, –10) and R (8, 14, 2c), then find the values of a, b and c.

Answer:

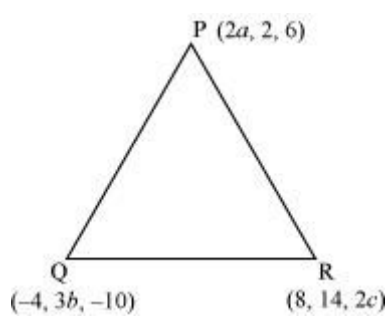

It is known that the coordinates of the centroid of the triangle, whose vertices are (x_1, y_1, z_1), (x_2, y_2, z_2) and (x_3, y_3, z_3), are $\left(\frac{x_1+x_2+x_3}{3}, \frac{y_1+y_2+y_3}{3}, \frac{z_1+z_2+z_3}{3}\right)$.

Therefore, coordinates of the centroid of ΔPQR

$$=\left(\frac{2a-4+8}{3}, \frac{2+3b+14}{3}, \frac{6-10+2c}{3}\right)=\left(\frac{2a+4}{3}, \frac{3b+16}{3}, \frac{2c-4}{3}\right)$$

It is given that origin is the centroid of ΔPQR.

$$\therefore (0,0,0)=\left(\frac{2a+4}{3}, \frac{3b+16}{3}, \frac{2c-4}{3}\right)$$
$$\Rightarrow \frac{2a+4}{3}=0, \frac{3b+16}{3}=0 \text{ and } \frac{2c-4}{3}=0$$
$$\Rightarrow a=-2, b=-\frac{16}{3} \text{ and } c=2$$

Thus, the respective values of a, b, and c are $-2, -\frac{16}{3}$, and 2.

Page No 279:

Question 4:

Find the coordinates of a point on y-axis which are at a distance of $5\sqrt{2}$ from the point P (3, –2, 5).

Answer:

If a point is on the y-axis, then x-coordinate and the z-coordinate of the point are zero.

Let A (0, b, 0) be the point on the y-axis at a distance of $5\sqrt{2}$ from point P (3, –2, 5).
Accordingly, $AP = 5\sqrt{2}$

$$\therefore AP^2 = 50$$
$$\Rightarrow (3-0)^2+(-2-b)^2+(5-0)^2=50$$
$$\Rightarrow 9+4+b^2+4b+25=50$$
$$\Rightarrow b^2+4b-12=0$$
$$\Rightarrow b^2+6b-2b-12=0$$
$$\Rightarrow (b+6)(b-2)=0$$
$$\Rightarrow b=-6 \text{ or } 2$$

Thus, the coordinates of the required points are (0, 2, 0) and (0, –6, 0).

Question 5:

A point R with x-coordinate 4 lies on the line segment joining the pointsP (2, –3, 4) and Q (8, 0, 10). Find the coordinates of the point R.

[Hint suppose R divides PQ in the ratio k: 1. The coordinates of the point R are given by $\left(\frac{8k+2}{k+1}, \frac{-3}{k+1}, \frac{10k+4}{k+1}\right)$]

Answer:

The coordinates of points P and Q are given as P (2, –3, 4) and Q (8, 0, 10).

Let R divide line segment PQ in the ratio k:1.

Hence, by section formula, the coordinates of point R are given by

$$\left(\frac{k(8)+2}{k+1}, \frac{k(0)-3}{k+1}, \frac{k(10)+4}{k+1}\right) = \left(\frac{8k+2}{k+1}, \frac{-3}{k+1}, \frac{10k+4}{k+1}\right)$$

It is given that the x-coordinate of point R is 4.

$$\therefore \frac{8k+2}{k+1} = 4$$
$$\Rightarrow 8k+2 = 4k+4$$
$$\Rightarrow 4k = 2$$
$$\Rightarrow k = \frac{1}{2}$$

Therefore, the coordinates of point R are $\left(4, \frac{-3}{\frac{1}{2}+1}, \frac{10\left(\frac{1}{2}\right)+4}{\frac{1}{2}+1}\right) = (4, -2, 6)$

Question 6:

If A and B be the points (3, 4, 5) and (–1, 3, –7), respectively, find the equation of the set of points P such that $PA^2 + PB^2 = k^2$, where k is a constant.

Answer:

The coordinates of points A and B are given as (3, 4, 5) and (–1, 3, –7) respectively.

Let the coordinates of point P be (x, y, z).

On using distance formula, we obtain

$$
\begin{aligned}
PA^2 &= (x-3)^2 + (y-4)^2 + (z-5)^2 \\
&= x^2 + 9 - 6x + y^2 + 16 - 8y + z^2 + 25 - 10z \\
&= x^2 - 6x + y^2 - 8y + z^2 - 10z + 50 \\
PB^2 &= (x+1)^2 + (y-3)^2 + (z+7)^2 \\
&= x^2 + 2x + y^2 - 6y + z^2 + 14z + 59
\end{aligned}
$$

Now, if $PA^2 + PB^2 = k^2$, then

$$
\begin{aligned}
&\left(x^2 - 6x + y^2 - 8y + z^2 - 10z + 50\right) + \left(x^2 + 2x + y^2 - 6y + z^2 + 14z + 59\right) = k^2 \\
&\Rightarrow 2x^2 + 2y^2 + 2z^2 - 4x - 14y + 4z + 109 = k^2 \\
&\Rightarrow 2\left(x^2 + y^2 + z^2 - 2x - 7y + 2z\right) = k^2 - 109 \\
&\Rightarrow x^2 + y^2 + z^2 - 2x - 7y + 2z = \frac{k^2 - 109}{2}
\end{aligned}
$$

Thus, the required equation is $x^2 + y^2 + z^2 - 2x - 7y + 2z = \frac{k^2 - 109}{2}$.
